CAT 2019 | SHIFT-1 | QUESTION PAPER

Time: 180 Mins **Total Marks:** 300

Important Instructions

(i) Total Number of Questions: 100
(ii) Number of Questions in Verbal Ability and Reading Comprehension (VARC): 34
(iii) Number of Questions in Data Interpretation and Logical Reasoning (DILR): 32
(iv) Number of Questions in Quantitative Ability (QA): 34
(v) 60 minutes are allotted to attempt each section.
(vi) 4 answer options for each MCQ type question.
(vii) Answers are typed in the given space on the computer screen for Non-MCQ.
(viii) For each correct answer: + 3 marks
(ix) Negative marking (Applicable for wrong answers in MCQs): - 1 mark

Verbal Ability and Reading Comprehension (VARC)

Directions (Q. 1 to 5): In the past, credit for telling the tale of Aladdin has often gone to Antoine Galland . . . the first European translator of Arabian Nights which started as a series of translations of an incomplete manuscript of a medieval Arabic story collection. . . But, though those tales were of medieval origin, Aladdin may be a more recent invention. Scholars have not found a manuscript of the story that predates the version published in 1712 by Galland, who wrote in his diary that he first heard the tale from a Syrian storyteller from Aleppo named Hanna Diyab. . .

Despite the fantastical elements of the story, scholars now think the main character may actually be based on a real person's real experiences. Though Galland never credited Diyab in his published translations of the Arabian Nights stories, Diyab wrote something of his own: a travelogue penned in the mid-18th century. In it, he recalls telling Galland the story of Aladdin and describes his own hard-knocks upbringing and the way he marveled at the extravagance of Versailles. The descriptions he uses were very similar to the descriptions of the lavish palace that ended up in Galland's version of the Aladdin story. Therefore, author Paulo Lemos Horta believes that "Aladdin might be the young Arab Maronite from Aleppo, marveling at the jewels and riches of Versailles."

For 300 years, scholars thought that the rags-to-riches story of Aladdin might have been inspired by the plots of French fairy tales that came out around the same time, or that the story was invented in the 18th century period as a byproduct of French Orientalism, a fascination with stereotypical exotic Middle Eastern luxuries that was prevalent then. The idea that Diyab might have based it on his own life — the experiences of a Middle Eastern man encountering the French, not vice-versa — flips the script. [According to Horta, "Diyab was ideally placed to embody the overlapping world of East and West, blending the storytelling traditions of his homeland with his youthful observations of the wonder of the 18th-century France."

To the scholars who study the tale, its narrative drama isn't the only reason storytellers keep finding reason to return to Aladdin. It reflects not only "a history of the French and the Middle East, but also a story about Middle Easterners coming to Paris and that speaks to our world today," as Horta puts it. "The day Diyab told the story of Aladdin to Galland, there were riots due to food shortages during the winter and spring of 1708 to 1709, and Diyab was sensitive to those people in a way that Galland is not. When you read this diary, you see this solidarity among the Arabs who were in Paris at the time. There is little in the writings of Gall and that would suggest that he was capable of developing a character like Aladdin with sympathy, but Diyab's memoir reveals a narrator adept at capturing the distinctive

psychology of a young protagonist, as well as recognizing the kinds of injustices and opportunities that can transform the path of any youthful adventurer."

Q. 1. All of the following serve as evidence for the character of Aladdin being based on Hanna Diyab EXCEPT:

(1) Diyab's narration of the original story to Galland.

(2) Diyab's humble origins and class struggles, as recounted in his travelogue.

(3) Diyab's description of the wealth of Versailles in his travelogue.

(4) Diyab's cosmopolitanism and cross-cultural experience.

Q. 2. Which of the following is the primary reason for why storytellers are still fascinated by the story of Aladdin?

(1) The traveller's experience that inspired the tale of Aladdin resonates even today.

(2) The archetype of the rags-to-riches story of Aladdin makes it popular even today.

(3) The tale of Aladdin documents the history of Europe and Middle East.

(4) The story of Aladdin is evidence of the eighteenth century French Orientalist attitude.

Q. 3. Which of the following does not contribute to the passage's claim about the authorship of Aladdin?

(1) The narrative sensibility of Diyab's travelogue.

(2) Galland's acknowledgment of Diyab in his diary.

(3) The story-line of many French fairy tales of the 18th century.

(4) The depiction of the affluence of Versailles in Diyab's travelogue.

Q. 4. The author of the passage is most likely to agree with which of the following explanations for the origins of the story of Aladdin?

(1) Basing it on his own life experiences, Diyab transmitted the story of Aladdin to Galland who included it in Arabian Nights.

(2) Galland derived the story of Aladdin from Diyab's travelogue in which he recounts his fascination with the wealth of Versailles.

(3) The story of Aladdin has its origins in an undiscovered, incomplete manuscript of a medieval Arabic collection of stories.

(4) Galland received the story of Aladdin from Diyab who, in turn, found it in an incomplete medieval manuscript.

Q. 5. Which of the following, if true, would invalidate the inversion that the phrase "flips the script" refers to?

(1) Diyab's travelogue described the affluence of the French city of Bordeaux, instead of Versailles.

(2) The French fairy tales of the eighteenth century did not have rags-to-riches plot lines like that of the tale of Aladdin.

(3) The description of opulence in Hanna Diyab's and Antoine Galland's narratives bore no resemblance to each other.

(4) Galland acknowledged in the published translations of Arabian Nights that he heard the story of Aladdin from Diyab.

Directions (Q. 6 to 10): *Read the passage carefully and answer the questions given*:

Contemporary internet shopping conjures a perfect storm of choice anxiety. Research has consistently held that people who are presented with a few options make better, easier decisions than those presented with many. . . . Helping consumers figure out what to buy amid an endless sea of choice online has become a cottage industry unto itself. Many brands and retailers now wield marketing buzzwords such as curation, differentiation, and discovery as they attempt to sell an assortment of stuff targeted to their ideal customer. Companies find such shoppers through the data gold mine of digital advertising, which can catalog people by gender, income level, personal interests, and more. Since Americans have lost the ability to sort through the sheer volume of the consumer choices available to them, a ghost now has to be in the retail machine, whether it's an algorithm, an influencer, or some snazzy ad tech to help a product follow you around the internet. Indeed, choice fatigue is one reason so many people gravitate toward lifestyle influencers on Instagram—the relentlessly chic young moms and perpetually vacationing 20-somethings—who present an aspirational worldview, and then recommend the products and services that help achieve it. . . .

For a relatively new class of consumer-products start-ups, th ere's another method entirely. Instead of making sense of a sea of existing stuff, these companies claim to disrupt stuff as Americans know it. Casper (mattresses), Glossier (makeup), Away (suitcases), and many others have sprouted up to offer consumers freedom from choice: The companies have a few aesthetically pleasing and supposedly highly functional options, usually at mid-range prices. They're selling nice things, but maybe more importantly, they're selling a confidence in those things, and an ability to opt out of the stuff rat race. . . .

One-thousand-dollar mattresses and $300 suitcases might solve choice anxiety for a certain tier of consumer, but the companies that sell them, along with those that attempt to massage the larger stuff economy into something navigable, are still just working within a consumer market that's broken in systemic ways. The presence of so much stuff in America might be more valuable if it were more evenly distributed, but stuff's creators tend to focus their energy on those who already have plenty. As options have expanded for people with disposable income, the opportunity to buy even basic things such as fresh food or quality diapers has contracted for much of America's lower classes.

For start-ups that promise accessible simplicity, their very structure still might eventually push them toward overwhelming variety. Most of these companies are based on hundreds of millions of dollars of venture capital, the investors of which tend to expect a steep growth rate that can't be achieved by selling one great mattress or one great sneaker. Casper has expanded into bedroom furniture and bed linens. Glossier, after years of marketing itself as no-makeup makeup that requires little skill to apply, recently launched a full line of glittering color cosmetics. There may be no way to opt out of stuff by buying into the right thing.

Q. 6. Which of the following hypothetical statements would add the least depth to the author's prediction of the fate of start-ups offering few product options?

(1) An exponential surge in their sales enables start-ups to meet their desired profit goals without expanding their product catalogue.

(2) Start-ups with few product options are no exception to the American consumer market that is deeply divided along class lines.

(3) With Casper and Glossier venturing into new product ranges, their regular customers start losing trust in the companies and their products.

(4) With the motive of promoting certain rival companies, the government decides to double the tax-rates for these start-ups.

Q. 7. Which one of the following best sums up the overall purpose of the examples of Casper and Glossier in the passage?

(1) They are exceptions to a dominant trend in consumer markets.

(2) They are increasing the purchasing power of poor Americans.

(3) They might transform into what they were exceptions to.

(4) They are facilitating a uniform distribution of commodities in the market.

Q. 8. A new food brand plans to launch a series of products in the American market. Which of the following product plans is most likely to be supported by the author of the passage?

(1) A range of 10 products priced between $5 and $10.

(2) A range of 25 products priced between $5 and $10.

(3) A range of 10 products priced between $10 and $25.

(4) A range of 25 products priced between $10 and $25.

Q. 9. All of the following, IF TRUE, would weaken the author's claims EXCEPT:

(1) the annual sale of companies that hired lifestyle influencers on Instagram for marketing their products were 40% less than those that did not.

(2) product options increased market competition, bringing down the prices of commodities, which, in turn, increased purchasing power of the poor.

(3) the empowerment felt by purchasers in buying a commodity were directly proportional to the number of options they could choose from.

(4) the annual sales growth of companies with fewer product options were higher than that of companies which curated their products for target consumers.

Q. 10. Based on the passage, all of the following can be inferred about consumer behaviour EXCEPT that:

(1) having too many product options can be overwhelming for consumers.

(2) too many options have made it difficult for consumers to trust products.

(3) consumers tend to prefer products by start-ups over those by established companies.

(4) consumers are susceptible to marketing images that they see on social media.

Directions (Q. 11 to 14): Scientists recently discovered that Emperor Penguins—one of Antarctica's most celebrated species—employ a particularly unusual technique for surviving the daily chill. As detailed in an article published today in the journal Biology Letters, the birds minimize heat loss by keeping the outer surface of their plumage below the temperature of the surrounding air. At the same time, the penguins' thick plumage insulates their body and keeps it toasty. . . .

The researchers analyzed thermo-graphic images . . . taken over roughly a month during June 2008. During that period, the average air temperature was 0.32 degrees Fahrenheit. At the same time, the majority of the plumage covering the penguins' bodies was even colder: the surface of their warmest body part, their feet, was an average 1.76 degrees Fahrenheit, but the plumage on their heads, chests and backs were –1.84, –7.24 and –9.76 degrees Fahrenheit respectively. Overall, nearly the entire outer surface of the penguins' bodies was below freezing at all times, except for their eyes and beaks. The scientists also used a computer simulation to determine how much heat was lost or gained from each part of the body - and discovered that by keeping their outer surface below air temperature, the birds might paradoxically be able to draw very slight amounts of heat from the air around them. The key to their trick is the difference between two different types of heat transfer: radiation and convection.

The penguins do lose internal body heat to the surrounding air through thermal radiation, just as our bodies do on a cold day. Because their bodies (but not surface plumage) are warmer than the surrounding air, heat gradually radiates outward over time, moving from a warmer material to a colder one. To maintain body temperature while losing heat, penguins, like all warm-blooded animals, rely on the metabolism of food. The penguins, though, have an additional strategy. Since their outer plumage is even colder than the air, the simulation showed that they might gain back a little of this heat through thermal convection—the transfer of heat via the movement of a fluid (in this case, the air). As the cold Antarctic air cycles around their bodies, slightly warmer air comes into contact with the plumage and donates minute amounts of heat back to the penguins, then cycles away at a slightly colder temperature.

Most of this heat, the researchers note, probably doesn't make it all the way through the plumage and back to the penguins' bodies, but it could make a slight difference. At the very least, the method by which a penguin's plumage wicks heat from the bitterly cold air that surrounds it helps to cancel out some of the heat that's radiating from its interior. And given the Emperors' unusually demanding breeding cycle, every bit of warmth counts. . . . Since [penguins trek as far as 75 miles to the coast to breed and male penguins] don't eat anything during [the incubation period of 64 days], conserving calories by giving up as little heat as possible is absolutely crucial.

Q. 11. Which of the following can be responsible for Emperor Penguins losing body heat?

(1) Food metabolism.

(2) Plumage.

(3) Reproduction process.

(4) Thermal convection.

Q. 12. All of the following, if true, would negate the findings of the study reported in the passage EXCEPT:

(1) the penguins' plumage were made of a material that did not allow any heat transfer through convection or radiation.

(2) the average temperature of the feet of penguins in the month of June 2008 were found to be 2.76 degrees Fahrenheit.

(3) the average air temperature recorded during the month of June 2008 in the area of study were -10 degrees Fahrenheit.

(4) the temperature of the plumage on the penguins' heads, chests and backs were found to be 1.84, 7.24 and 9.76 degrees Fahrenheit respectively.

Q. 13. Which of the following best explains the purpose of the word "paradoxically" as used by the author?

(1) Keeping their body colder helps penguins keep their plumage warmer.
(2) Heat gain through radiation happens despite the heat loss through convection.
(3) Heat loss through radiation happens despite the heat gain through convection.
(4) Keeping a part of their body colder helps penguins keep their bodies warmer.

Q. 14. In the last sentence of paragraph 3, "slightly warmer air" and "at a slightly colder temperature" refer to _____ AND _____ respectively:

(1) the cold Antarctic air whose temperature is higher than that of the plumage AND the fall in temperature of the Antarctic air after it has transmitted some heat to the plumage.
(2) the cold Antarctic air which becomes warmer because of the heat radiated out from penguins' bodies AND the fall in temperature of the surrounding air after thermal convection.
(3) the air trapped in the plumage which is warmer than the Antarctic air AND the fall in temperature of the trapped plumage air after it radiates out some heat.
(4) the air inside penguins' bodies kept warm because of metabolism of food AND the fall in temperature of the body air after it transfers some heat to the plumage.

Directions (Q. 15 to 19): "Free of the taint of manufacture" - that phrase, in particular, is heavily loaded with the ideology of what the Victorian socialist William Morris called the "anti-scrape", or an anticapitalist conservationism (not conservatism) that solaced itself with the vision of a preindustrial golden age. In Britain, folk may often appear a cosy, fossilised form, but when you look more closely, the idea of folk - who has the right to sing it, dance it, invoke it, collect it, belong to it or appropriate it for political or cultural ends - has always been contested territory. . . .

In our own time, though, the word "folk" has achieved the rare distinction of occupying fashionable and unfashionable status simultaneously. Just as the effusive floral prints of the radical William Morris now cover genteel sofas, so the revolutionary intentions of many folk historians and revivalists have led to music that is commonly regarded as parochial and conservative. And yet - as newspaper columns periodically rejoice - folk is hip again, influencing artists, clothing and furniture designers, celebrated at music festivals, awards ceremonies and on TV, reissued on countless record labels. Folk is a sonic "shabby chic", containing elements of the uncanny and eerie, as well as an antique veneer, a whiff of Britain's heathen dark ages. The very obscurity and anonymity of folk music's origins open up space for rampant imaginative fancies.

Cecil Sharp, who wrote about this subject, believed that folk songs existed in constant transformation, a living example of an art form in a perpetual state of renewal. "One man sings a song, and then others sing it after him, changing what they do not like" is the most concise summary of his conclusions on its origins. He compared each rendition of a ballad to an acorn falling from an oak tree; every subsequent iteration sows the song anew. But there is tension in newness. In the late 1960s, purists were suspicious of folk songs recast in rock idioms. Electrification, however, comes in many forms. For the early-20th-century composers such as Vaughan Williams and Holst, there were thunderbolts of inspiration from oriental mysticism, angular modernism and the body blow of the First World War, as well as input from the rediscovered folk tradition itself.

For the second wave of folk revivalists, such as Ewan MacColl and AL Lloyd, starting in the 40s, the vital spark was communism's dream of a post-revolutionary New Jerusalem. For their younger successors in the 60s, who thronged the folk clubs set up by the old guard, the lyrical freedom of Dylan and the unchained melodies of psychedelia created the conditions for folkrock's own golden age, a brief Indian summer that lasted from about 1969 to 1971. Four decades on, even that progressive period has become just one more era ripe for fashionable emulation and pastiche. The idea of a folk tradition being exclusively confined to oral transmission has become a much looser, less severely guarded concept. Recorded music and television, for today's metropolitan generation, are where the equivalent of folk memories are seeded.

Q. 15. At a conference on folk forms, the author of the passage is least likely to agree with which one of the following views?

(1) Folk forms, in their ability to constantly adapt to the changing world, exhibit an unusual poise and homogeneity with each change.

(2) The plurality and democratising impulse of folk forms emanate from the improvisation that its practitioners bring to it.

(3) The power of folk resides in its contradictory ability to influence and be influenced by the present while remaining rooted in the past.

(4) Folk forms, despite their archaic origins, remain intellectually relevant in contemporary times.

Q. 16. The primary purpose of the reference to William Morris and his floral prints is to show:

(1) that despite its archaic origins, folk continues to remain a popular tradition.

(2) the pervasive influence of folk on contemporary art, culture, and fashion.

(3) that what is once regarded as radical in folk, can later be seen as conformist.

(4) that what was once derided as genteel is now considered revolutionary.

Q. 17. The author says that folk "may often appear a cosy, fossilised form" because:

(1) folk is a sonic "shabby chic" with an antique veneer.

(2) of its nostalgic association with a pre-industrial past.

(3) it has been arrogated for various political and cultural purposes.

(4) the notion of folk has led to several debates and disagreements.

Q. 18. Which of the following statements about folk revivalism of the 1940s and 1960s cannot be inferred from the passage?

(1) Electrification of music would not have happened without the influence of rock music.

(2) Even though it led to folk-rock's golden age, it wasn't entirely free from critique.

(3) It reinforced Cecil Sharp's observation about folk's constant transformation.

(4) Freedom and rebellion were popular themes during the second wave of folk revivalism.

Q. 19. All of the following are causes for plurality and diversity within the British folk tradition EXCEPT:

(1) that British folk continues to have traces of pagan influence from the dark ages.

(2) paradoxically, folk forms are both popular and unpopular.

(3) the fluidity of folk forms owing to their history of oral mode of transmission.

(4) that British folk forms can be traced to the remote past of the country.

Directions (Q. 20 to 24): As defined by the geographer Yi-Fu Tuan, topophilia is the affective bond between people and place. His 1974 book set forth a wide-ranging exploration of how the emotive ties with the material environment vary greatly from person to person and in intensity, subtlety, and mode of expression. Factors influencing one's depth of response to the environment include cultural background, gender, race, and historical circumstance, and Tuan also argued that there is a biological and sensory element. Topophilia might not be the strongest of human emotions—indeed, many people feel utterly indifferent toward the environments that shape their lives - but when activated it has the power to elevate a place to become the carrier of emotionally charged events or to be perceived as a symbol.

Aesthetic appreciation is one way in which people respond to the environment. A brilliantly colored rainbow after gloomy afternoon showers, a busy city street alive with human interaction—one might experience the beauty of such landscapes that had seemed quite ordinary only moments before or that are being newly discovered. This is quite the opposite of a second topophilic bond, namely that of the acquired taste for certain landscapes and places that one knows well. When a place is home, or when a space has become the locus of memories or the means of gaining a livelihood, it frequently evokes a deeper set of attachments than those predicated purely on the visual. A third response to the environment also depends on the human senses but may be tactile and olfactory, namely a delight in the feel and smell of air, water, and the earth.

Topophilia—and its very close conceptual twin, sense of place—is an experience that, however elusive, has inspired recent architects and planners. Most notably, new urbanism seeks to counter the perceived

placelessness of modern suburbs and the decline of central cities through neo-traditional design motifs. Although motivated by good intentions, such attempts to create places rich in meaning are perhaps bound to disappoint. As Tuan noted, purely aesthetic responses often are suddenly revealed, but their intensity rarely is longlasting. Topophilia is difficult to design for and impossible to quantify, and its most articulate interpreters have been self-reflective philosophers such as Henry David Thoreau, evoking a marvelously intricate sense of place at Walden Pond, and Tuan, describing his deep affinity for the desert.

Topophilia connotes a positive relationship, but it often is useful to explore the darker affiliations between people and place. Patriotism, literally meaning the love of one's terra patria or homeland, has long been cultivated by governing elites for a range of nationalist projects, including war preparation and ethnic cleansing. Residents of upscale residential developments have disclosed how important it is to maintain their community's distinct identity, often by casting themselves in a superior social position and by reinforcing class and racial differences. And just as a beloved landscape is suddenly revealed, so too may landscapes of fear cast a dark shadow over a place that makes one feel a sense of dread or anxiety—or topophobia.

Q. 20. In the last paragraph, the author uses the example of "Residents of upscale residential developments" to illustrate the:

(1) manner in which environments are designed to minimise the social exclusion of their clientele.

(2) introduction of nationalist projects by such elites to produce a sense of dread or topophobia.

(3) social exclusivism practised by such residents in order to enforce a sense of racial or class superiority.

(4) sensitive response to race and class problems in upscale residential developments.

Q. 21. Which one of the following comes closest in meaning to the author's understanding of topophilia?

(1) Scientists have found that most creatures, including humans, are either born with or cultivate a strong sense of topography.

(2) The tendency of many cultures to represent their land as "motherland" or "fatherland" may be seen as an expression of their topophilia.

(3) Nomadic societies are known to have the least affinity for the lands through which they traverse because they tend to be topophobic.

(4) The French are not overly patriotic, but they will refuse to use English as far as possible, even when they know it well.

Q. 22. Which one of the following best captures the meaning of the statement, "Topophilia is difficult to design for and impossible to quantify . . ."?

(1) The deep anomie of modern urbanisation led to new urbanism's intricate sense of place.

(2) Architects have to objectively quantify spaces and hence cannot be topophilic.

(3) Philosopher-architects are uniquely suited to develop topophilic design.

(4) People's responses to their environment are usually subjective and so cannot be rendered in design.

Q. 23. The word "topophobia" in the passage is used:

(1) to represent a feeling of dread towards particular spaces and places.

(2) to signify the fear of studying the complex discipline of topography.

(3) to signify feelings of fear or anxiety towards topophilic people.

(4) as a metaphor expressing the failure of the homeland to accommodate non-citizens.

Q. 24. Which of the following statements, if true, could be seen as not contradicting the arguments in the passage?

(1) New Urbanism succeeded in those designs where architects collaborated with their clients.

(2) Generally speaking, in a given culture, the ties of the people to their environment vary little in significance or intensity.

(3) The most important, even fundamental, response to our environment is our tactile and olfactory response.

(4) Patriotism, usually seen as a positive feeling, is presented by the author as a darker form of topophilia.

Directions (Q. 25 to 34): The passage given below is followed by four summaries. Choose the option that best captures the author's position.

Q. 25. Vance Packard's The Hidden Persuaders alerted the public to the psychoanalytical techniques used by the advertising industry. Its premise was that advertising agencies were using depth interviews to identify hidden consumer motivations, which were then used to entice consumers to buy goods. Critics and reporters often wrongly assumed that Packard was writing mainly about subliminal advertising. Packard never mentioned the word subliminal, however, and devoted very little space to discussions of "subthreshold" effects. Instead, his views largely aligned with the notion that individuals do not always have access to their conscious thoughts and can be persuaded by supraliminal messages without their knowledge.

(1) Packard held that advertising as a 'hidden persuasion' understands the hidden motivations of consumers and works at the supraliminal level, though the people targeted have no awareness of being persuaded.

(2) Packard held that advertising as a 'hidden persuasion' builds on peoples' conscious thoughts and awareness, by understanding the hidden motivations of consumers and works at the subliminal level.

(3) Packard argued that advertising as a 'hidden persuasion' works at the supraliminal level, wherein the people targeted are aware of being persuaded, after understanding the hidden motivations of consumers and works.

(4) Packard argued that advertising as a 'hidden persuasion' understands the hidden motivations of consumers and works at the subliminal level, on the subconscious level of the awareness of the people targeted.

Q. 26. The four sentences (labelled 1, 2, 3, 4) given below, when properly sequenced would yield a coherent paragraph. Decide on the proper sequence of the order of the sentences and key in the sequence of the four numbers as your answer.

(1) People with dyslexia have difficulty with print-reading, and people with autism spectrum disorder have difficulty with mind-reading.

(2) An example of a lost cognitive instinct is mind-reading: our capacity to think of ourselves and others as having beliefs, desires, thoughts and feelings.

(3) Mind-reading looks increasingly like literacy, a skill we know for sure is not in our genes, since scripts have been around for only 5,000-6,000 years.

(4) Print-reading, like mind-reading varies across cultures, depends heavily on certain parts of the brain, and is subject to developmental disorders.

Q. 27. Five sentences related to a topic are given below. Four of them can be put together to form a meaningful and coherent short paragraph. Identify the odd one out.

Choose its number as your answer and key it in.

(1) His idea to use sign language was not a compl etely new idea as Native Americans used hand gestures to communicate with other tribes.

(2) Ancient Greek philosopher Aristotle, for example, observed that men who are deaf are incapable of speech.

(3) People who were born deaf were denied the right to sign a will as they were "presumed to understand nothing; because it is not possible that they have been able to learn to read or write."

(4) Pushback against this prejudice began in the 16th century when Pedro Ponce de León created a formal sign language for the hearing impaired.

(5) For millennia, people with hearing impairments encountered marginalization because it was believed that language could only be learned by hearing the spoken word.

Q. 28. The four sentences (labelled 1, 2, 3, 4) given below, when properly sequenced would yield a coherent paragraph. Decide on the proper sequence of the order of the sentences

and key in the sequence of the four numbers as your answer.

(1) If you've seen a little line of text on websites that says something like "cus tomers who bought this also enjoyed that" you have experienced this collaborative filtering firsthand.

(2) The problem with these algorithms is that they don't take into account a host of nuances and circumstances that might interfere with their accuracy.

(3) If you just bought a gardening book for your cousin, you might get a flurry of links to books about gardening, recommended just for you! - the algorithm has no way of knowing you hate gardening and only bought the book as a gift.

(4) Collaborative filtering is a mathematical algorithm by which correlations and cooccurrences of behaviors are tracked and then used to make recommendations.

Q. 29. A distinguishing feature of language is our ability to refer to absent things, known as displaced reference. A speaker can bring distant referents to mind in the absence of any obvious stimuli. Thoughts, not limited to the here and now, can pop into our heads for unfathomable reasons. This ability to think about distant things necessarily precedes the ability to talk about them. Thought precedes meaningful referential communication. A prerequisite for the emergence of human-like meaningful symbols is that the mental categories they relate to can be invoked even in the absence of immediate stimuli.

(1) Displaced reference is particular to humans and thoughts pop into our heads for no real reason.

(2) Thoughts precede all speech acts and these thoughts pop up in our heads even in the absence of any stimulus.

(3) Thoughts are essential to communication and only humans have the ability to think about objects not present in their surroundings.

(4) The ability to think about objects not present in our environment precedes the development of human communication.

Q. 30. Physics is a pure science that seeks to understand the behavior of matter without regard to whether it will afford any practical benefit. Engineering is the correlative applied science in which physical theories are put to some specific use, such as building a bridge or a nuclear reactor. Engineers obviously rely heavily on the discoveries of physicists, but an engineer's knowledge of the world is not the same as the physicist's knowledge. In fact, an engineer's know-how will often depend on physical theories that, from the point of view of pure physics, are false. There are some reasons for this. First, theories that are false in the purest and strictest sense are still sometimes very good approximations to the true ones, and often have the added virtue of being much easier to work with. Second, sometimes the true theories apply only under highly idealized conditions which can only be created under controlled experimental situations. The engineer finds that in the real world, theories rejected by physicists yield more accurate predictions than the ones that they accept.

(1) Though engineering draws heavily from pure science, it contributes to knowledge, by incorporating the constraints and conditions in the real world.

(2) Engineering and physics fundamentally differ on matters like building a bridge or a nuclear reactor.

(3) The relationship between pure and applied science is strictly linear, with the pure science directing applied science, and never the other way round.

(4) The unique task of the engineer is to identify, understand, and interpret the design constraints to produce a successful result.

Q. 31. Five sentences related to a topic are given below. Four of them can be put together to form a meaningful and coherent short paragraph. Identify the odd one out.

Choose its number as your answer and key it in.

(1) One argument is that actors that do not fit within a single, well-defined category may suffer an "illegitimacy discount".

(2) Others believe that complex identities confuse audiences about an organization's role or purpose.

(3) Some organizations have complex and multidimensional identities that span or combine categories, while other organizations possess narrow identities.

(4) Identity is one of the most important features of organizations, but there exist opposing views among sociologists about how identity affects organizational performance.

(5) Those who think that complex identities are beneficial point to the strategic advantages of ambiguity, and organizations' potential to differentiate themselves from competitors.

Q. 32. Five sentences related to a topic are given below in a jumbled order. Four of them form a coherent and unified paragraph. Identify the odd sentence that does not go with the four. Key in the number of the option that you choose.

(1) 'Stat' signaled something measurable, while 'matic' advertised free labour; but 'tron', above all, indicated control.

(2) It was a totem of high modernism, the intellectual and cultural mode that decreed no process or phenomenon was too complex to be grasped, managed and optimized.

(3) Like the heraldic shields of ancient knights, these morphemes were painted onto the names of scientific technologies to proclaim one's history and achievements to friends and enemies alike.

(4) The historian Robert Proctor at Stanford University calls the suffix '-tron', along with '-matic' and '-stat', embodied symbols.

(5) To gain the suffix was to acquire a proud and optimistic emblem of the electronic and atomic age.

Q. 33. The four sentences (labelled 1, 2, 3, 4) given below, when properly sequenced would yield a coherent paragraph. Decide on the proper sequence of the order of the sentences and key in the sequence of the four numbers as your answer.

(1) We'll all live under mob rule until then, which doesn't help anyone.

(2) Perhaps we need to learn to condense the feedback we receive online so that 100 replies carry the same weight as just one.

(3) As we grow more comfortable with social media conversations being part of the way we interact every day, we are going to have to learn how to deal with legitimate criticism.

(4) A new norm will arise where it is considered unacceptable to reply with the same point that dozens of others have already.

Q. 34. The four sentences (labelled 1, 2, 3, 4) given below, when properly sequenced would yield a coherent paragraph. Decide on the proper sequence of the order of the sentences and key in the sequence of the four numbers as your answer.

(1) Metaphors may map to similar meanings across languages, but thei r subtle differences can have a profound effect on our understanding of the world.

(2) Latin scholars point out carpe diem is a horticultural metaphor that, particularly seen in the context of its source, is more accurately translated as "plucking the day," evoking the plucking and gathering of ripening fruits or flowers, enjoying a moment that is rooted in the sensory experience of nature, unrelated to the force implied in seizing.

(3) The phrase carpe diem, which is often translated as "seize the day and its accompanying philosophy, has gone on to inspire countless people in how they live their lives and motivates us to see the world a little differently from the norm

(4) It's an example of one of the more telling ways that we mistranslate metaphors from one language to another, revealing in the process our hidden assumptions about what we really value.

Data Interpretation and Logical Reasoning (DILR)

Directions (Q. 1 to 4): *Read the following passage carefully and answer the questions that follow.*

Comprehension: A new game show on TV has 100 boxes numbered 1, 2, ..., 100 in a row, each containing a mystery prize. The prizes are items of different types, *a*, *b*, *c*, ..., in decreasing order of value. The most expensive item is of type *a*, a diamond ring, and there is exactly one of these. You are told that the number of items atleast doubles as you move to the next type. For example, there would be atleast twice as many items of type *b* as of type *a*, atleast twice as many items of type *c* as of type *b* and so on. There is no particular order in which the prizes are placed in the boxes.

Q. 1. What is the minimum possible number of different types of prizes?

Q. 2. What is the maximum possible number of different types of prizes?

Q. 3. Which of the following is not possible?

(1) There are exactly 75 items of type *e*.
(2) There are exactly 30 items of type *b*.
(3) There are exactly 45 items of type *c*.
(4) There are exactly 60 items of type *d*.

Q. 4. You ask for the type of item in box 45. Instead of being given a direct answer, you are told that there are 31 items of the same type as box 45 in boxes 1 to 44 and 43 items of the same type as box 45 in boxes 46 to 100.

What is the maximum possible number of different types of items?

(1) 5 **(2)** 6
(3) 4 **(4)** 3

Directions (Q. 5 to 8): *Read the following passage carefully and answer the questions that follow.*

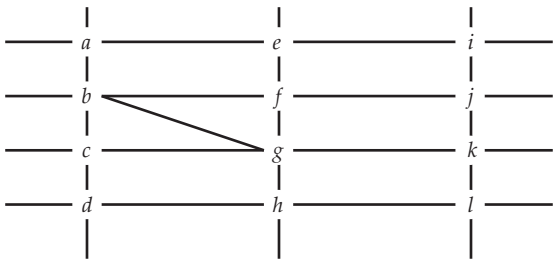

The figure below shows the street map for a certain region with the street intersections marked from *a* through *l*. A person standing at an intersection can see along straight lines to other intersections that are in her line of sight and all other people standing at these intersections. For example, a person standing at intersection *g* can see all people standing at intersections *b, c, e, f, h,* and *k*. In particular, the person standing at intersection *g* can see the person standing at intersection *e* irrespective of whether there is a person standing at intersection *f*.

Six people U, V, W, X, Y, and Z, are standing at different intersections. No two people are standing at the same intersection.

The following additional facts are known:

1. X, U, and Z are standing at the three corners of a triangle formed by three street segments.
2. X can see only U and Z.
3. Y can see only U and W.
4. U sees V standing in the next intersection behind Z.
5. W cannot see V or Z.
6. No one among the six is standing at intersection *d*.

Q. 5. Who is standing at intersection *a*?

(1) W **(2)** Y
(3) No one **(4)** V

Q. 6. Who can V see?

(1) Z only **(2)** U, W and Z only
(3) U and Z only **(4)** U only

Q. 7. What is the minimum number of street segments that X must cross to reach Y?

(1) 1 **(2)** 4
(3) 2 **(4)** 3

Q. 8. Should a new person stand at intersection *d*, who among the six would see?

(1) W and X only **(2)** U and W only
(3) U and Z only **(4)** V and X only

Directions (Q. 9 to 12): *Read the following passage carefully and answer the questions that follow.*

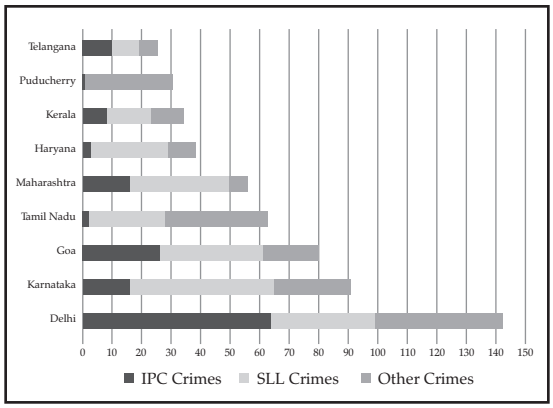

Comprehension: The Ministry of Home Affairs is analysing crimes committed by foreigners in different states and union territories (UT) of India. All cases refer to the ones registered against foreigners in 2016.

The number of cases - classified into three categories: IPC crimes, SLL crimes and other crimes - for nine states/UTs are shown in the figure below. These nine belong to the top ten states/UTs in terms of the total number of cases registered. The remaining state (among top ten) is West Bengal, where all the 520 cases registered were SLL crimes.

The table below shows the ranks of the ten states/UTs mentioned above among ALL states/UTs of India in terms of the number of cases registered in each of the three category of crimes. A state/UT is given rank *r* for a category of crimes if there are (*r* – 1) states/UTs having a larger number of cases registered in that category of crimes. For example, if two states have the same number of cases in a category, and exactly three other states/UTs have larger numbers of cases registered in the same category, then both the states are given rank 4 in that category. Missing ranks in the table are denoted by *.

	IPC Crimes	SLL Crimes	Other Crimes
Delhi	*	*	*
Goa	*	4	*
Haryana	8	6	*
Karnataka	3	2	*
Kerala	*	9	*
Maharashtra	3	4	8
Puducherry	13	29	*
Tamil Nadu	11	7	*
Telangana	6	9	8
West Bengal	17	*	16

Q. 9. What is the rank of Kerala in the 'IPC crimes' category?

Q. 10. In the two states where the highest total number of cases are registered, the ratio of the total number of cases in IPC crimes to the total number in SLL crimes is closest to

(1) 3 : 2 **(2)** 19 : 20
(3) 11 : 10 **(4)** 1 : 9

Q. 11. Which of the following is DEFINITELY true about the ranks of states/UT in the 'other crimes' category?

(i) Tamil Nadu: 2 **(ii)** Puducherry: 3
(1) both (i) and (ii) (2) only (ii)
(3) neither (i) nor (ii) (4) only (i)

Q. 12. What is the sum of the ranks of Delhi in the three categories of crimes?

Directions (Q. 13 to 16): *Read the following passage carefully and answer the questions that follow.*

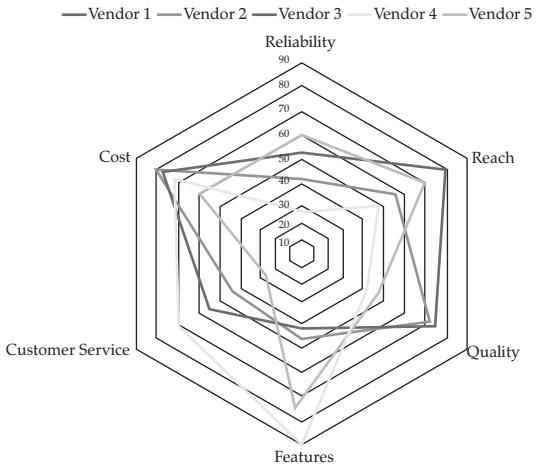

Comprehension: Five vendors are being considered for a service. The evaluation committee evaluated each vendor on six aspects: Cost, Customer Service, Features, Quality, Reach, and Reliability. Each of these evaluations are on a scale of 0 (worst) to 100 (perfect). The evaluation scores on these aspects are shown in the radar chart. For example, Vendor 1 obtains a score of 52 on Reliability, Vendor 2 obtains a score of 45 on Features and Vendor 3 obtains a score of 90 on Cost.

Q. 13. On which aspect is the median score of the five vendors the least?

(1) Customer Service
(2) Cost
(3) Reliability
(4) Quality

Q. 14. A vendor's final score is the average of their scores on all six aspects. Which vendor has the highest final score?

(1) Vendor 4 **(2)** Vendor 2
(3) Vendor 1 **(4)** Vendor 3

Q. 15. List of all the vendors who are among the top two scorers on the maximum number of aspects is:

(1) Vendor 2, Vendor 3 and Vendor 4
(2) Vendor 1 and Vendor 5
(3) Vendor 2 and Vendor 5
(4) Vendor 1 and Vendor 2

Q. 16. List of all the vendors who are among the top three vendors on all six aspects is:

(1) Vendor 1 and Vendor 3
(2) Vendor 1
(3) Vendor 3
(4) None of the Vendors

Directions (Q. 17 to 20): *Read the following passage carefully and answer the questions that follow.*

Comprehension: A supermarket has to place 12 items (coded A to L) in shelves numbered 1 to 16. Five of these items are types of biscuits, three are types of candies and the rest are types of savouries. Only one item can be kept in a shelf. Items are to be placed such that all items of same type are clustered together with no empty shelf between items of the same type and at least one empty shelf between two different types of items. At most two empty shelves can have consecutive numbers.

The following additional facts are known:

1. A and B are to be placed in consecutively numbered shelves in increasing order.
2. I and J are to be placed in consecutively numbered shelves both higher number *d* than the shelves in which A and B are kept.
3. D, E and F are savouries and are to be placed in consecutively numbered shelves in increasing order after all the biscuits and candies.
4. K is to be placed in shelf number 16.
5. L and J are items of the same type, while H is an item of a different type.
6. C is a candy and is to be placed in a shelf preceded by two empty shelves.
7. L is to be placed in a shelf preceded by exactly one empty shelf.

Q. 17. In how many different ways can the items be arranged on the shelves?

(1) 8 **(2)** 4
(3) 2 **(4)** 1

Q. 18. Which of the following items is not a type of biscuit?

(1) L **(2)** A
(3) B **(4)** G

Q. 19. Which of the following can represent the numbers of the empty shelves in a possible arrangement?

(1) 1, 7, 11, 12 **(2)** 1, 5, 6, 12
(3) 1, 2, 6, 12 **(4)** 1, 2, 8, 12

Q. 20. Which of the following statements is necessarily true?

(1) All biscuits are kept before candies.
(2) There are two empty shelves between the biscuits and the candies.
(3) All candies are kept before biscuits.
(4) There are at least four shelves between items B and C.

Directions (Q. 21 to 24): *Read the following passage carefully and answer the questions that follow.*

Six players - Tanzi, Umeza, Wangdu, Xyla, Yonita and Zeneca competed in an archery tournament. The tournament had three compulsory rounds, Rounds 1 to 3. In each round every player shot an arrow at a target. Hitting the centre of the target (called bull's eye) fetched the highest score of 5. The only other possible scores that a player could achieve were 4, 3, 2 and 1. Every bull's eye score in the first three rounds gave a player one additional chance to shoot in the bonus rounds, Rounds 4 to 6. The possible scores in Rounds 4 to 6 were identical to the first three.

A player's total score in the tournament was the sum of his/her scores in all rounds played by him/her. The table below presents partial information on points scored by the players after completion of the tournament. In the table, NP means that the player did not participate in that round, while a hyphen means that the player participated in that round and the score information is missing.

	Round-1	Round-2	Round-3	Round-4	Round-5	Round-6
Tanzi	-	4	-	5	NP	NP
Umeza	-	-	-	1	2	NP
Wangdu	-	4	-	NP	NP	NP
Xvla	-	-	-	1	5	-
Yonita	-	-	3	5	NP	NP
Zeneca	-	-	-	5	5	NP

The following facts are also known:

1. Tanzi, Umeza and Yonita had the same total score.
2. Total scores for all players, except one, were in multiples of three.
3. The highest total score was one more than double of the lowest total score.
4. The number of players hitting bull's eye in Round 2 was double of that in Round 3.
5. Tanzi and Zeneca had the same score in Round 1 but different scores in Round 3.

Q. 21. What was the highest total score?

(1) 25 **(2)** 21
(3) 24 **(4)** 23

Q. 22. What was Zeneca's total score?

(1) 21 **(2)** 22
(3) 23 **(4)** 24

Q. 23. Which of the following statements is true?

(1) Xyla's score was 23.
(2) Zeneca's score was 23.
(3) Zeneca was the highest scorer.
(4) Xyla was the highest scorer.

Q. 24. What was Tanzi's score in Round 3?

(1) 4 **(2)** 5
(3) 3 **(4)** 1

Directions (Q. 25 to 28): *Read the following passage carefully and answer the questions that follow.*

The following table represents addition of two six-digit numbers given in the first and the second rows, while the sum is given in the third row. In the representation, each of the digits 0, 1, 2, 3, 4, 5, 6, 7, 8, 9 has been coded with one letter among A, B, C, D, E, F, G, H, J, K, with distinct letters representing distinct digits.

		B	H	A	A	G	F
+		A	H	J	F	K	F
	A	A	F	G	C	A	F

Q. 25. Which digit does the letter A represent?

Q. 26. Which digit does the letter B represent?

Q. 27. Which among the digits 3, 4, 6 and 7 cannot be represented by the letter D?

Q. 28. Which among the digits 4, 6, 7 and 8 cannot be represented by the letter G.

Directions (Q. 29 to 32): *Read the following passage carefully and answer the questions that follow.*

Comprehension: Princess, Queen, Rani and Samragni were the four finalists in a dance competition. Ashman, Badal, Gagan and Dyu were the four music composers who individually assigned items to the dancers. Each dancer had to individually perform in two dance items assigned by the different composers. The first item performed by the four dancers were all assigned by different music composers. No dancer performed her second item before the performance of the first item by any other dancer. The dancers performed their second items in the same sequence of their performance of their first items.

The following additional facts are known:

(a) No composer who assigned item to Princess, assigned any item to Queen.
(b) No composer who assigned item to Rani, assigned any item to Samragni.
(c) The first performance was by Princess; this item was assigned by Badal.
(d) The last performance was by Rani; this item was assigned by Gagan.
(e) The items assigned by Ashman were performed consecutively. The number of performances between items assigned by each of the remaining composers was the same.

Q. 29. Which of the following is TRUE?

(1) The second performance was composed by Dyu.
(2) The third performance was composed by Dyu.
(3) The third performance was composed by Ashman.
(4) The second performance was composed by Gagan.

Q. 30. Which of the following is FALSE?

(1) Samragni did not perform in any item composed by Ashman.
(2) Princess did not perform in any item composed by Dyu.
(3) Rani did not perform in any item composed by Badal.
(4) Queen did not perform in any item composed by Gagan.

Q. 31. The sixth performance was composed by:

(1) Badal **(2)** Dyu
(3) Ashman **(4)** Gagan

Q. 32. Which pair of performances were composed by the same composer?

(1) The first and the seventh
(2) The third and the seventh
(3) The second and the sixth
(4) The first and the sixth

Quantitative Aptitude (QA)

Q. 1. In a class, 60% of the students are girls and the rest are boys. There are 30 more girls than boys. If 68% of the students, including 30 boys, pass an examination, the percentage of the girls who do not pass is

Q. 2. If $(5.55)^x = (0.555)^y = 1000$, then the value of $\frac{1}{x} - \frac{1}{y}$ is:

(1) $\frac{1}{3}$ (2) 3

(3) 1 (4) $\frac{2}{5}$

Q. 3. With rectangular axes of co-ordinates, the number of paths from (1, 1) to (8, 10) via (4, 6), where each step from any point (x, y) is either to $(x, y + 1)$ or to $(x + 1, y)$, is:

Q. 4. A club has 256 members of whom 144 can play football, 123 can play tennis, and 132 can play cricket. Moreover, 58 members can play both football and tennis, 25 can play both cricket and tennis, while 63 can play both football and cricket. If every member can play at least one game, then the number of members who can play only tennis is:

(1) 38 (2) 32

(3) 45 (4) 43

Q. 5. In a circle of radius 11 cm, CD is a diameter and AB is a chord of length 20.5 cm. If AB and CD intersect at a point E inside the circle and CE has length 7 cm, then the difference of the lengths of BE and AE, in cm, is

(1) 2.5 (2) 1.5

(3) 3.5 (4) 0.5

Q. 6. Meena scores 40% in an examination and after review, even though her score is increased by 50%, she fails by 35 marks. If her post-review score is increased by 20%, she will have 7 marks more than the passing score. The percentage score needed for passing the examination is

(1) 60 (2) 80

(3) 70 (4) 75

Q. 7. Corners are cut off from an equilateral triangle T to produce a regular hexagon H. Then, the ratio of the area of H to the area of T is

(1) 2 : 3 (2) 4 : 5

(3) 5 : 6 (4) 3 : 4

Q. 8. Let T be the triangle formed by the straight line $3x + 5y - 45 = 0$ and the co-ordinate axes. Let the circumcircle of T have radius of length L, measured in the same unit as the coordinate axes. Then, the integer closest to L is:

Q. 9. For any positive integer n, let $f(n) = n(n + 1)$ if n is even, and $f(n) = n + 3$ if n is odd. If m is a positive integer such that $8f(m + 1) - f(m) = 2$, then m equals

Q. 10. If the population of a town is p in the beginning of any year then it becomes $3 + 2p$ in the beginning of the next year. If the population in the beginning of 2019 is 1000, then the population in the beginning of 2034 will be

(1) $(1003)^{15} + 6$ (2) $(997)^{15} - 3$

(3) $(997)2^{14} + 3$ (4) $(1003)2^{15} - 3$

Q. 11. A person invested a total amount of ₹15 lakh. A part of it was invested in a fixed deposit earning 6% annual interest, and the remaining amount was invested in two other deposits in the ratio 2 : 1, earning annual interest at the rates of 4% and 3%, respectively. If the total annual interest income is ₹76000, then the amount (in ₹ lakh) invested in the fixed deposit was

Q. 12. The product of two positive numbers is 616. If the ratio of the difference of their cubes to the cube of their difference is 157 : 3, then the sum of the two numbers is:

(1) 58 (2) 85

(3) 50 (4) 95

Q. 13. On selling a pen at 5% loss and a book at 15% gain, Karim gains ₹7. If he sells the pen at 5% gain and the book at 10% gain, he gains ₹13. What is the cost price of the book in Rupees?

(1) 95 (2) 85

(3) 80 (4) 100

Q. 14. Two cars travel the same distance starting at 10:00 a.m. and 11:00 a.m., respectively, on the same day. They reach their common destination at the same point of time. If the first car travelled for at least 6 hours, then the highest possible value of the percentage by which the speed of the second car could exceed that of the first car is

(1) 20 (2) 30

(3) 25 (4) 10

Q. 15. At their usual efficiency levels, A and B together finish a task in 12 days. If A had worked half as efficiently as she usually does, and B had worked thrice as efficiently as he usually does, the task would have been completed in 9 days. How many days would A take to finish the task if she works alone at her usual efficiency?

(1) 18 (2) 12
(3) 24 (4) 36

Q. 16. If $a_1 + a_2 + a_3 + ... + a_n = 3(2^{n+1} - 2)$, for every $n \geq 1$, then a_{11} equals

Q. 17. The number of the real roots of the equation $2\cos(x(x+1)) = 2^x + 2^{-x}$ is:
(1) 2 (2) 1
(3) Infinite (4) 0

Q. 18. The income of Amala is 20% more than that of Bimala and 20% less than that of Kamala. If Kamala's income goes down by 4% and Bimala's goes up by 10%, then the percentage by which Kamala's income would exceed Bimala's is nearest to
(1) 31 (2) 29
(3) 28 (4) 32

Q. 19. In a race of three horses, the first beat the second by 11 metres and the third by 90 metres. If the second beat the third by 80 metres, what was the length, in metres, of the racecourse?

Q. 20. If $a_1, a_2, ...$ are in A.P., then, $\frac{1}{\sqrt{a_1}+\sqrt{a_2}} + \frac{1}{\sqrt{a_2}+\sqrt{a_3}} + ... + \frac{1}{\sqrt{a_n}+\sqrt{a_{n+1}}}$ is equal to

(1) $\frac{n}{\sqrt{a_1}+\sqrt{a_{n+1}}}$ (2) $\frac{n-1}{\sqrt{a_1}+\sqrt{a_{n-1}}}$

(3) $\frac{n-1}{\sqrt{a_1}+\sqrt{a_n}}$ (4) $\frac{n}{\sqrt{a_1}-\sqrt{a_{n+1}}}$

Q. 21. AB is a diameter of a circle of radius 5 cm. Let P and Q be two points on the circle so that the length of PB is 6 cm, and the length of AP is twice that of AQ. Then the length, in cm, of QB is nearest to
(1) 9.3 (2) 7.8
(3) 9.1 (4) 8.5

Q. 22. One can use three different transports which move at 10, 20, and 30 kmph, respectively. To reach from A to B, Amal took each mode of transport $\frac{1}{3}$ of his total journey time, while Bimal took each mode of transport $\frac{1}{3}$ of the total distance. The percentage by which Bimal's travel time exceeds Amal's travel time is nearest to
(1) 22 (2) 20
(3) 19 (4) 21

Q. 23. Amala, Bina, and Gouri invest money in the ratio 3 : 4 : 5 in fixed deposits having respective annual interest rates in the ratio 6 : 5 : 4. What is their total interest income (in ₹) after a year, if Bina's interest income exceeds Amala's by ₹250?
(1) 6350 (2) 6000
(3) 7000 (4) 7250

Q. 24. If m and n are integers such that $(\sqrt{2})^{19}3^4 4^2 9^m 8^n = 3^n 16^m (4\sqrt{64})$ then m is:
(1) – 20 (2) – 24
(3) – 12 (4) – 16

Q. 25. A chemist mixes two liquids 1 and 2. One litre of liquid 1 weighs 1 kg and one litre of liquid 2 weighs 800 gm. If half litre of the mixture weighs 480 gm, then the percentage of liquid 1 in the mixture, in terms of volume, is
(1) 80 (2) 70
(3) 85 (4) 75

Q. 26. Let x and y be positive real numbers such that $\log_5(x+y) + \log_5(x-y) = 3$, and $\log_2 y - \log_2 x = 1 - \log_2 3$. Then xy equals:
(1) 150 (2) 25
(3) 100 (4) 250

Q. 27. If the rectangular faces of a brick have their diagonals in the ratio $3 : 2\sqrt{3} : \sqrt{15}$, then the ratio of the length of the shortest edge of the brick to that of its longest edge is:
(1) $\sqrt{3} : 2$ (2) $1 : \sqrt{3}$
(3) $2 : \sqrt{5}$ (4) $\sqrt{2} : \sqrt{3}$

Q. 28. Let S be the set of all points (x, y) in the x-y plane such that $|x| + |y| \leq 2$ and $|x| \geq 1$. Then, the area, in square units, of the region represented by S equals

Q. 29. The number of solutions to the equation $|x|(6x^2 + 1) = 5x^2$ is

Q. 30. Three men and eight machines can finish a job in half the time taken by three machines and eight men to finish the same job. If two machines can finish the job in 13 days, then how many men can finish the job in 13 days?

Q. 31. The product of the distinct roots of $|x^2 - x - 6| = x + 2$ is

(1) – 16 (2) – 4
(3) – 24 (4) – 8

Q. 32. The wheels of bicycles A and B have radii 30 cm and 40 cm, respectively. While traveling a certain distance, each wheel of A required 5000 more revolutions than each wheel of B. If bicycle B traveled this distance in 45 minutes, then its speed, in km per hour, was

(1) 18π (2) 14π
(3) 16π (4) 12π

Q. 33. Consider a function f satisfying $f(x + y) = f(x) f(y)$ where x, y are positive integers, and $f(1) = 2$. If $f(a + 1) + f(a + 2) + ... + f(a + n) = 16(2^n - 1)$ then a is equal to

Q. 34. Ramesh and Gautam are among 22 students who write an examination. Ramesh scores 82.5. The average score of the 21 students other than Gautam is 62. The average score of all the 22 students is one more than the average score of the 21 students other than Ramesh. The score of Gautam is

(1) 53 (2) 51
(3) 48 (4) 49

Answer Key

Verbal Ability and Reading Comprehension (VARC)

1. (1)	2. (1)	3. (3)	4. (1)	5. (3)	6. (1)	7. (3)	8. (1)
9. (4)	10. (2)	11. (3)	12. (2)	13. (4)	14. (1)	15. (1)	16. (3)
17. (2)	18. (1)	19. (2)	20. (3)	21. (2)	22. (4)	23. (1)	24. (4)
25. (1)	26. 2341	27. (2)	28. 4123	29. (4)	30. (1)	31. (1)	32. (2)
33. 3241	34. 3241						

Data Interpretation and Logical Reasoning (DILR)

1. 2	2. 6	3. (3)	4. (1)	5. (3)	6. (3)	7. (3)	8. (1)
9. 5	10. (4)	11. (1)	12. 5	13. (1)	14. (4)	15. (2)	16. (3)
17. (3)	18. (4)	19. (3)	20. (4)	21. (1)	22. (4)	23. (4)	24. (4)
25. 1	26. 9	27. 7	28. 6	29. (1)	30. (4)	31. (1)	32. (4)

Quantitative Aptitude (QA)

1. 20	2. (2)	3. 3920	4. (4)	5. (4)	6. (3)	7. (1)	8. 9
9. 10	10. (4)	11. 9	12. (3)	13. (3)	14. (1)	15. (1)	16. 6144
17. (4)	18. (1)	19. 880	20. (1)	21. (3)	22. (1)	23. (4)	24. (3)
25. (1)	26. (1)	27. (2)	28. 2	29. 5	30. 13	31. (1)	32. (3)
33. 3	34. (2)						

CAT 2019 | SHIFT-1 | SOLVED PAPER

Answers and Explanations

Verbal Ability and Reading Comprehension (VARC)

1. Option (1) is correct.

These lines, "In it, he recalls telling Galland the story of Aladdin and describes his own hard-knocks upbringing and the way he marveled at the extravagance of Versailles.", you can infer that Diyab' was humble origins and class struggles. So, option (2) is eliminated. "Diyab wrote something of his own: a travelogue penned in the mid-18th century. In it, he recalls telling Galland the story of Aladdin [and] describes his own hard-knocks upbringing and the way he marveled at the extravagance of Versailles. The descriptions he uses were very similar to the descriptions of the lavish palace that ended up in Galland's version of the Aladdin story." These lines make clear that character of Aladdin being based on Hanna Diyab's life. So, option (3) is eliminated.

From the lines, "Diyab was ideally placed to embody the overlapping world of East and West, blending the storytelling traditions of his, homeland with his youthful observations of the wonder of 18th-century France", of paragraph 3, option (4) can be inferred.

From the last line of the first paragraph it can be derived that Diyab narrated the original story to Galland, but just because Diyab narrated the original story to Gallant, it does not mean that the story is based upon Diyab himself.

2. Option (1) is correct.

The passage states, 'It reflects not only "a history of the French and the Middle East, but also a story about Middle Easterners coming to Paris and that speaks to our world today," as Horta puts it.' This suggests it is still relevant today which is reflected in option (1). Rest of the options do not reason why the story is still popular.

3. Option (3) is correct.

The passage supports its claim about the authorship of Aladdin citing the narrative sensibility of Diyab's travelogue ('There is little in the writings of Galland that would suggest that he was capable of developing a character like Aladdin with sympathy, but Diyab's memoir reveals a narrator adept at capturing the distinctive psychology of a young protagonist...'). So, option (1) is eliminated.

Galland's acknowledgment of Diyab in his diary contributes to the claims about the authorship of Aladdin. ('Galland... wrote in his diary that he first heard the tale from a Syrian storyteller from Aleppo named Hanna Diyab).' So, option (2) is eliminated.

The depiction of the affluence of Versailles in Diyab's travelogue is similar to the depiction of Galland's version of the Aladdin's story and Galland acknowledged of Diyab in his diary. This contributes to the claims about the authorship of Aladdin. So, option (4) is eliminated.

Paragraph 3 states: though scholars thought for many years that the story line of Aladdin's was inspired by plots of French fairy tales of the time, the evidence suggesting that Diyab based the story on his own life flips the script. This was a story of a young Arab in France, not the other way around.

4. Option (1) is correct.

From the last line of the first paragraph it can be derived that Diyab narrated the original story to Galland. And Galland wrote the Arabian Nights from the third paragraph one can infer that the author believes that Diyab might have based it on his own life. Option (3) and (4) are factually incorrect.

Option (2) seems to be tempting but it distorts the fact given in the passage. The option suggests that Gallant derived the story of Aladdin from Diyab's travelogue, but the passage suggests that he heard the tale from Diyab.

5. **Option (3) is correct.**

The opulence described isn't one witnessed by a French adventurer encountering the exotic Middle East but that of a Middle Eastern observer encountering the wonder of 18th century France is what 'flips the script' (reverses the situation) consistent with the passage. The descriptions of the opulence of Versailles match the description of the lavish Middle Eastern palace in Aladdin's story. But if the descriptions did not match, there is no question of the script being flipped. So, option 3, would invalidate the idea that Galland's story reverses the point of view of the narrative.

6. **Option (1) is correct.**

To provide depth means to provide substance. So,when we rephrase the question, we understand that we have to choose an option which goes against the author's prediction. The passage states that the startups offering fewer product options will be forced to expand their product catalogue to meet their investor's expectations of steep growth. But if an exponential surge in their sales enables start-ups to meet their desired profit goals without expanding their product catalogue, then they won't need to expand their catalogue. This will contradict the author's prediction. Hence option (1) is the correct answer.

Option (2) provides support to the author's argument by saying that start-ups are no exceptions. If start-ups already exist in the market then for sake of growth they might have to expand their product catalogue.

Option (3) also supports the argument. If the start-ups start losing their costumers then there will be more pressure to expand their product catalogue.

If government increases the tax rate upon the start-ups, then they have to expand their product catalogue for survival and for making profit. So, option (4) also supports the author's argument.

7. **Option (3) is correct.**

The author introduces these two companies to provide example of the exceptions to the dominant trend of flooding consumers with choice. But the author further adds up that due to steep growth expectation of investors these companies will be pushed toward overwhelming variety. Means they will become what they are exceptions of. Hence, option (3) is the correct answer.

Option (1) is true according to the passage. But it does not sum up the overall purpose of the example. They definitely break the dominant trend in the consumer market but the author further adds up that they end up becoming what they are exception of. Hence, option (a) is an incorrect option.

Option (2) is incorrect because it contradicts to the claims made in the passage.

Option (4) is also incorrect because the passage suggests these startups are targeting a selected band of customers and do not have offering for lower-class customers. Hence, there is no uniform distribution.

8. **Option (1) is correct.**

The author of this passage argues that because of so many choices customers face choice anxiety. He also states: "As options have expanded for people with disposable income, the opportunity to buy even basic things such as fresh food or quality diapers has contracted for much of America's lower classes." Taking these statements in consideration you can infer that the author will support something with less product options and lesser price range. Both these criteria have been fulfilled by option (1). Hence, option (1) is the answer.

9. **Option (4) is correct.**

Rephrase the question and you understand that you have to select an option that would not weaken the author's claim.

Option (1) weakens the author's claim. The author's claim is: "choice fatigue is one reason so many people gravitate toward lifestyle influencers on Instagram". This means the companies, which have lifestyle influencers, are more likely to perform better.

Option (2) weakens the author's claim. The passage states: "As options have expanded for people with disposable income, the opportunity to buy even basic things such as fresh food or quality diapers has contracted for much of America's lower classes. "This means."

This suggests that purchasing power of poor has not been increased.

Option (3) also weakens the author's claim. The passage states: 'research has consistently held that people who are presented with a few options make better, easier decisions than those presented with many'. So, the empowerment felt by purchasers in buying a commodity were directly proportional to the number of options they could choose from, it is contrary to the author's claim.

Option (4) asserts that sales growth of companies with fewer product options was higher than that of the companies, which curate their products for target customers. This option strengthens the author's argument, because it relates sales growth with fewer product options. And the passage suggests that ample of product options create fatigue among costumers. Hence, Option (4) is the answer.

10. Option (2) is correct.

The passage states: "Since Americans have lost the ability to sort through the sheer volume of the consumer choices available to them". From this statement option (1) can be easily inferred.

There is no mention of the facts given in option (3). So, option (3) is the correct answer.

Option (4) can be inferred from: 'Indeed, choice fatigue is one reason so many people gravitate toward lifestyle influencers on Instagram...'

The paragraph suggests that sea of existing options is creating anxiety among costumers. It further suggests for companies with limited product options sell confidence to their costumers: 'selling nice things, but maybe more importantly, *they're selling a confidence in those things*,". From this option (2), which talks of costumer's difficulty in trusting product because of so many available choices, can be inferred. Hence, option (2) is the answer.

11. Option (3) is correct.

From the last paragraph of the passage: "And given the Emperors' unusually demanding breeding cycle…….absolutely crucial." It is understood that breeding cycle is responsible for heat loss.

Option (1) is incorrect, because in paragraph 3 it is mentioned that to maintain temperature like all warm-blooded animals penguin also rely on the metabolism of food. This shows that food metabolism helps the creature in keeping itself warm.

Option (2) is rightly eliminated because as per the passage plumage is something that helps penguins to keep themselves warm.

Option (4) is incorrect. The passage suggests that since the outer plumage of penguin has lesser temperature than the outer atmosphere, thermal convection is responsible for heat gain and not for heat loss.

12. Option (2) is correct.

If you rephrase the question stem, it says that you have to look for an option which does not negate the finding of the study mentioned in the passage. The study suggests that the Emperor penguins keep their body warm by keeping the temperature of their outer plumage lower than that of their surrounding air.

The penguins' cannot minimize heat loss using their plumage if their plumage were made of a material that did not allow any heat transfer through convection or radiation. This negates the findings of the study. So, option (1) is incorrect.

Option (3) is incorrect. Because the passage suggests that to stop heat loss the temperature of the outer plumage should be lower than the surrounding air. It is mentioned in the passage that the temperature of the plumage on the penguins' heads, chests and backs were found to be – 1.84, – 7.24 and – 9.76°F respectively and if the outer temperature as per the question were to be – 10°F instead of 0.32°F reported in the study then the plumage would be much warmer than the surrounding air. This will result in heat loss in penguins.

Option (4) is rightly eliminated. If the temperature of the plumage on the penguins' heads, chests and backs were found to be 1.84, 7.24 and 9.76°F respectively, then the plumage of the penguins would be warmer than the outer surrounding. This will result in heat loss.

Option (2) states: 'the temperature of feet of penguins in the month of June 2008 was found to be 2.76°F.' This does not affect the findings of the study. Since the transfer of heat takes place through the plumage, variation in the temperature of any body part will not create any difference in the conclusion of the study.

13. Option (4) is correct.

Option (1) is contradictory to the passage. The passage states penguins keep their outer plumage temperature lower than that of their surroundings.

Option (2) is also contradictory to the information given in the passage. Option says heat loss happens through convection and heat gain happens through radiation, but the passage states opposite to this.

Option (3) does not show any contradiction. Hence, it is also incorrect.

The word 'paradoxically' is used to express contradiction present in the passage. Penguins manage to draw heat from cold Antarctic air by keeping their outer plumage temperature lower than the surrounding air. This is best expressed in option (4).

14. Option (1) is correct.

As the paragraph shows that penguins draw heat from outer atmosphere through thermal convection. Their outer plumage is colder than their surrounding air, when slightly warmer air of surroundings comes in contact with the plumage the surrounding air donates little heat back to the penguins and then cycles away at a slightly colder temperature.

15. Option (1) is correct.

The passage is about the perpetual state of renewal folk music is under and about the plurality and diversity observed in the British folk tradition. So option (1), which says folks exhibit an unusual poise and homogeneity with each change, is definitely contrary to the author's view.

From Cecil Sharpe's description of folk: 'each rendition of a ballad to an acorn falling from an oak tree; every subsequent iteration sows the song anew'. Option (2) can be inferred.

The author describes folk as sonic 'shabby chic' (stylish while being, at the same time, old), and having 'the rare distinction of occupying fashionable and unfashionable status simultaneously'. From this option (3) can be inferred.

From the following lines of paragraph two: 'folk is hip again, influencing artists, clothing and furniture designers, celebrated at music festivals, awards ceremonies and on TV, reissued on countless record labels'. Option (4) can be easily inferred.

16. Option (3) is correct.

From the lines by Morris in the paragraph: 'Just as the effusive floral prints of *the radical William Morris now cover genteel sofas*, so the revolutionary intentions of many folk historians and revivalists have led to music that is commonly regarded as parochial and conservative.', you can understand that what once thought as revolutionary later becomes traditional and conservative. This is rephrased in option (3).

17. Option (2) is correct.

The line quoted in the question is mentioned in the first paragraph. The description of folks as "cosy" and "fossilized" suggests that folks tend to be checked out nostalgically, as one thing old school and set within the past. Additionally note the relation to 'vision of a preindustrial golden age' within the previous line. Explain the reason.

Rest of the options, though mentioned in the paragraph, do not answer the question. They are the arguments given by the author in efforts to explain the contested territory of the idea of floks.

18. Option (1) is correct.

The passage states that the folk songs of 1960s were reshaped in rock music, a development which folk purists did not appreciate because it involved electrification of folk music. On the basis of this one cannot say that electrification of music would not have happened without the influence of rock music. Thus, option (1) can't be inferred from the passage.

The last paragraph says that folk revivalism in 1940s and 1960s 'created the conditions for folk rock's own golden age'. The purists of 1960s did not appreciate the changes in rock music. Also the author mentions that 'there is tension in newness. This proofs folk revivalism during this period was not entirely free of critique. So, option (2) can be inferred.

From the lines, 'For the early-20th-century composers such as Vaughan Williams and Holst, there were thunderbolts of inspiration from oriental mysticism, angular modernism and the body blow of the first world war, as well as input from the rediscovered folk tradition itself', option (3) can be inferred.

From the lines, 'For their younger successors in the 60s, who thronged the folk clubs set up by the old guard, *the lyrical freedom of Dylan* and the *unchained melodies of psychedelia* created the conditions for folk rock's own golden age...', option (4) can be inferred.

19. Option (2) is correct.

The author states that folk is: 'living example of an art form in a perpetual state of renewal'. He asserts that folk has 'elements of the uncanny and eerie, as well as an antique veneer, a whiff of Britain's heathen dark ages' and that 'the very obscurity and anonymity of folk music's origins open up space for rampant imaginative fancies.'

Remember that the author mentions the oral mode of transmission, the fact that that British folk forms can be traced to the remote past of the country (antique veneer) and traces of pagan influence from the dark ages (heathen dark ages) as factors that influence the constant transformation seen in folk music. So, options (1), (3) and (4) can be eliminated.

Option (2) says folk forms are both popular and unpopular. This does not have any impact on the diversity in British folk tradition.

20. Option (3) is correct.

The passage states that 'residents of upscale residential developments have disclosed how important it is to maintain their community's distinct identity, often by casting themselves in a superior social position and by reinforcing class and racial differences.' This is asserted to show how topophilia may be used to reinforce class and racial differences and feeling of superiority. The same is rejected in option (3).

Option (1) is incorrect since it contradicts the author's assertion. The author asserts that topophilia is used to reinforce class superiority.

Option (2) is incorrect because it suggests instilling jingoism in one class will create topophillia. This is not relevant at all.

Option (4) is rightly eliminated. The passage suggests that these people consider themselves superior, but the option suggest sensitive response which is not correct as per the passage.

21. Option (2) is correct.

The passage suggests- 'topophilia is the affective bond between people and places'.

Option (1) is eliminated because as per the passage 'topophillia' is emotional relation with place, but the option deals with language.

Option (3) is incorrect because it talks about topography and the passage suggests that topography and topophilla are not the same.

Option (4) is incorrect since, it talks about 'topophobia' and not 'topophilla'.

Option (2) rightly represents the author's opinion about topophilla, since representing their land as 'motherland' or 'fatherland' shows emotional connect with the land.

22. Option (4) is correct.

From the passage it is clear that people's responses to their environment are subjective, sudden and short-lived that is why is difficult to design and impossible to quantify. This is stated in option (4).

Option (1) is incorrect because it is not related to the passage. 'Anomie' means lack of moral, which is not mentioned in the passage.

Option (2) is also wrong because it has nothing to do with topophilla being difficult or easy. Option (3) is too broad in terms of scope to be correct.

23. Option (1) is correct.

From the lines: "And just as a beloved landscape is suddenly revealed, so too may landscapes of fear cast a dark shadow over a place that makes one feel a sense of dread or anxiety—or topophobia." Definition of topophobia is clear. This is being rephrased in option (1).

Option (2) is incorrect because it talks about topography.

Option (3) is ruled out because it talks about dread towards people whereas the passage talks about dread about places.

Option (4) is not related to topophobia.

24. Option (4) is correct.

Option (1) contradicts the argument given in paragraph 3. Paragraph 3 mentions: 'Although motivated by good intentions, such attempts to create places rich in meaning are perhaps bound to disappoint.'

Option (2) is also contradictory to the argument in the passage. The passage suggests that the emotive ties with the material environment vary greatly from person to person and in intensity, subtlety, and mode of expression but the option says the ties of the people to

their environment vary little in significance or intensity.

Option (3) is vague because the passage merely mentions tactile and olfactory response as 'a third response to the environment', not the most important or fundamental.

Option (4) says patriotism, usually seen as a positive feeling, is presented by the author as a darker form of topophilia—does not contradict the arguments in the passage. Because the passage quotes,' "Topophilia connotes a positive relationship, but it often is useful to explore the darker affiliations between people and place.

25. Option (1) is correct.

The passage states that advertising agencies identify hidden consumer motivation—thoughts that consumers are not aware they have. They use this to persuade costumers buy things without costumers being aware of this. Packard understood this and gave a theory related to this. His theory was majorly related to supraliminal (above the threshold of consciousness) advertising not to subliminal advertising. Option (1) encompasses all the key ideas aptly.

Option (2) is rightly eliminated, because it asserts that Packard's theory focuses upon subliminal advertising.

Option (3) is ruled out, because the option says that people who are being targeted are aware of the persuasion but the passage states opposite to it.

Option (4) is also ruled out. The passage says that advertising works at supraliminal level but the option says advertising works at subliminal level.

26. Correct answer is [2341].

Statement (2) introduces the idea of the paragraph 'mind-reading'. 34 is a mandatory pair. 3 talks that mind-reading looks like literacy and 4 adds to this, explaining that print-reading, like mind-reading, is subject to development disorders. Sentence 1 gives examples of both print-reading and mind-reading. So, the correct order is 2341.

27. Option (2) is correct.

The paragraph is about the prejudices against the deaf. Statement (5) introduces the topic. And statement (3) elaborates the idea of sentence (5). Statement (4) extends it by talking about the pushback against this in the 16th century with the creation of a formal sign language. Statement (1) is in continuation of statement (4). Statement (2) is about observation by Aristotle, which doesn't connect with the flow of the rest of the sentences. Hence, option (2) is odd one out.

28. Correct answer is [4123].

The main idea of the paragraph 'collaborative filtering'. Statement (4) introduces this and is the opening sentence. Statement (1) gives an example of functioning of collaborative filtering. So, 1 follows 4. Statement (2) talks about the problem with collaborative filtering. Sentence 3 gives an example to support 2. Hence, the right order is 4123.

29. Option (4) is correct.

The paragraph says that the capability to think about different things precedes meaningful referential communication. This is aptly summed up in option (4).

Option (2) is an extreme option. It talks about "all speech acts", but the passage talks about only meaningful referential communication. So, option (2) is eliminated.

Options (1) and (3) are ruled out because they state that the ability to think about distant objects—is unique to humans. But the passage doesn't suggest this.

30. Option (1) is correct.

The main idea of the passage is that though engineers heavily rely upon the discoveries of physicists, but engineers also know how is shaped by conditions in the real world. This is summed up in option (1). Hence, option (1) is the answer.

Option (2) states that engineering and physics "fundamentally differ", which is factually incorrect.

Option (3) is eliminated because it says the relationship between pure and applied science as "strictly linear", which is clearly incorrect based on the contents of the given paragraph.

Option (4) is eliminated because it focuses only upon 'unique task of the engineer' and ignores the relationship between physics and engineering.

31. Option (1) is correct.

All the sentences are related to organizations, detailing how identity affects organizational performance. Only option (1) talks about actors fitting in a specific category. Thus, this is an unrelated idea and odd one out.

32. Option (2) is correct.

Statement (4) is an obvious opener, as it introduces the subject of the passage-'suffixes '-stat', '-tron' and '-matic'.' Statement (3) draws analogy and statement (1) carry forwards the idea by talking about these three suffixes. Out of 2 and 5, 5 talks about suffixes and 2 talks about thinking behind high modernism. Hence, option (2) is odd one out.

33. Correct answer is [3241].

Statement (3) is the best opening sentence for the paragraph, because it introduces the idea of legitimate criticism in social media conversations. Statement (2) carries forward the idea in (3), suggesting that we need to learn to "condense" the feedback we receive online. Statement (4) further adds to (2), stating that a "new norm" is likely to arise over feedback repeating the same point over and over. Sentence (1) is best placed at the end of the paragraph. So, the correct order is 3241.

34. Correct answer is [3241].

At first glance you may feel that opening sentence can be sentence (1), but after careful reading you will get that the passage is about a phrase 'carpe dime'. So the opening statement will be sentence (3). Since statement (2) is contrasts this to the original Latin meaning. So, '2' follows '3'. Sentence (4) uses ' it's' and talks about the mistranslation of metaphors, which is being discussed in sentence (2) & (3). Sequence is 324. Since sentence (1) can be either opening or concluding sentence. Here, it is concluding the paragraph. So, the right order is 3241.

Data Interpretation and Logical Reasoning (DILR)

Solution for Questions 1 to 4:

1. Correct answer is [2].

Minimum no. of different types of prizes = 2

As $a = 1$ and $b = 99$

2. Correct answer is [6].

As number of items in next type is atleast twice of previous one.

So, $a = 1, b = 2, c = 4, d = 8, e = 16$ and $d = 69$

Total types = 6

If taking of type then minimum no. of awards

$= 1 + 2 + 4 + 8 + 16 + 32 + 64 = 127$

which is not possible.

3. Option (3) is correct.

As if $c = 45$

So, $a = 1, b = 2, c = 45$ then d must be atleast 90.

Then, total $= 1 + 2 + 45 + 90 = 138$

which is not possible.

4. Option (1) is correct.

The total number of item from 1 to 100 which are same type as in box 45

$= 31 + 1 + 43$

$= 75$

Now of maximize the number of items

$a = 1, b = 2, c = 4, d = 18$ and $e = 75$ (given)

There can be maximum 5 types of items.

Solution for Questions 5 to 8:

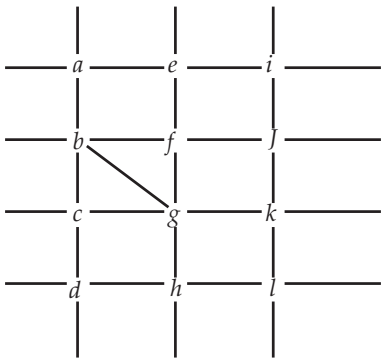

Point 1: X, U and Z are standing at three corners of triangle.

So, (b, f, g) intersections will be X, U and Z.

or (b, c, g) intersections will be X, U, Z.

Point 2: X can see only U, Z.

Point 3: Y can see only U, W.

Point 4: U see V standing next intersection behind Z.

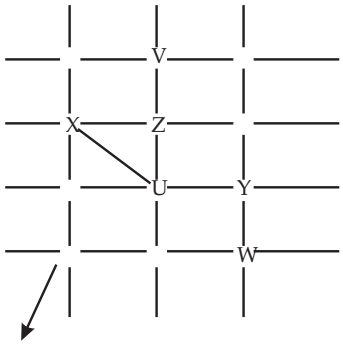

Vacant according to point 6.

and according to point 5 W cannot see V or Z.

So, above diagram is only possible arrangement.

5. Option (3) is correct.

As shown in above diagram *a* intersection is vacant. No one is there.

6. Option (3) is correct.

As shown above V, Z, U are in one line intersection. So, U can see Z & U.

7. Option (3) is correct.

C = 2

As shown from X to Y there are two segments to cross from X → U and U → Y.

8. Option (1) is correct.

W & X only.

If any person stand at intersection *d*.

So, at *b* → X and at *l* → W will at cross section where *d* standing person can see them.

Hence, a new person stand at intersection *d* can **see** W & X only.

Solution for Questions 9 to 12:

Approx. tabulation from Graph:

States	IPC Crime	SLL Crime	Other Crime
Telangana	3-4	14-15	6-7
Puducherry	1	0	30
Kerala	7-8	15-16	10-11
Haryana	3-4	25-26	9-10
Maharashtra	15-16	35-36	5-6
Tamil Nadu	2-3	25-26	35-36
Goa	25-26	35-36	18-18
Karnataka	15-16	48-49	25-26
Delhi	63-64	35-36	42-43
West Bengal	0	520	0

9. Correct answer is [5]

States	Rank
Delhi	–
Goa	–
Haryana	8
Karnataka	3
Kerala	–
Maharashtra	3
Puducherry	13
Tamil Nadu	11
Telangana	6
West Bengal	17

JPC crime in Delhi approx. = 63

in Goa = 15

in Kerala = 7

JPC crime rank in Telangana is 6 which has less crime then Kerala.

Which means the rank of Kerala can be less than or equal to 5.

Now, as there are two states with Rank 3 so no state would be rank 4.

So, Kerala rank = 5

10. Option (4) is correct.

Highest cases registered in West Bengal & Delhi

Total number of IPC crime = 63 (approx.)

Total number of SLL crime = 520 + 35

= 555 (approx.)

Hence, ratio = 63 : 555

= 1 : 9 approx.

11. Option (1) is correct.

Rank of Maharashtra and Telangana in other crime = 8

As per tabulated data Rank 1 in other crime is Delhi

Then, Rank 2 = Tamil Nadu

Rank 3 = Puducherry

12. Correct answer is [5].

Rank

	IPC crime		SLL crime		Other crime
Delhi	1	+	3	+	1

= 5

Solution for Questions 13 to 16:

Approx. tabulated form:

Parameter	Vendor 1	Vendor 2	Vendor 3	Vendor 4	Vendor 5
Reliability	50	40	75	25	60
Reach	80	60	65	45	70
Quality	75	70	65	40	50
Feature	40	45	55	90	75
Customer service	55	40	50	70	30
Cost	75	80	90	70	50

13. Option (1) is correct.

Medium of reliability [25, 40, 50, 60, 75] = 50

For reach [45, 60, 65, 70, 80] = 65

Quality [40, 50, 65, 70, 75] = 65

Feature [40, 45, 55, 75, 90] = 55

Customer service [40, 40, 50, 55, 70] = 50

Cost [50, 70, 75, 80, 90] = 75

Either reliability or cost.

Now check graph for more exact value

For reliability ≈ 52

For customer service ≈ 50

14. Option (4) is correct.

Average of

$$\text{Vendor 1} = \frac{50+80+75+40+55+75}{5} = 62.5$$

$$\text{Vendor 2} = \frac{40+60+70+45+40+80}{6} = 55.8$$

$$\text{Vendor 3} = \frac{75+65+65+55+50+90}{6} = 66.6$$

$$\text{Vendor 4} = \frac{25+45+40+90+70+70}{6} = 56.6$$

$$\text{Vendor 5} = \frac{60+70+50+75+30+50}{6} = 55.8$$

So, vendor 3 has highest score.

15. Option (2) is correct.

Vendor

Top 2 in reliability → 3, 5

Reach → 1, 5

Quality → 1, 2

Feature → 4, 5

Customer service → 1, 4

Cost → 2, 3

So, Vendor 1 → in 3 items

& Vendor 5 → in 3 items

so, option 2 → Vendor 1 and Vendor 5

16. Option (3) is correct.

Top 3 in Reliability → 1, 3, 5

Reach → 1, 3, 5

Quality → 1, 2, 3

Feature → 3, 4, 5

Customer service → 1, 3, 4

Cost → 1, 2, 3

only Vendor 3 ranks among top 3 in all six parameters.

Solution for Questions 17 to 20:

Given, Total items = 12

and, Total shelves = 16 (numbered 1 to 16)

Out of 12 items: 5 biscuits, 3 candies and 4 savouries

From point 3: D, E and F are savouries and to be placed after biscuit and candies

[Biscuit / Candies] | D | E | F | -

OR Savouries

From point 4: K is in 16th number shelf.

From (3) and (4)

		13	14	15	16
Biscuit	Candies	D	E	F	K

Point 1: A & B consecutive self. So they must be same type as there is no gap in between same type of items.

A | B → same

From point 2: If J are same type but after A, B shelf and order not defined.

From point 5: L & J are same type and in above point I & J are of same type.

Means I, J, L are of same type,

And H is different.

From point 6: C is a candy and preceded by two empty self.

Conclusion 1:

Total biscuits = 5

Candies = 3

C → Candy

H → Candy

[A, B and C of same category then candies be 4 which is not possible.]

So, C, H, G are candies.

Conclusion : A, B, I, J, L are biscuits.

1	2	3	4	5	6	7	8	9	10	11	12	13	14	15	16
–	L	A	B	I/J	I/J	–	–	C	H/G	H/G	–	D	E	F	K

or

1	2	3	4	5	6	7	8	9	10	11	12	13	14	15	16
–	–	C	H/G	H/G	–	L	A	B	F/J	I/J		D	E	F	K

17. Option (3) is correct.

There are two types of arrangements.

18. Option (4) is correct.

Item G is not a type of biscuit.

19. Option (3) is correct.

Empty selves

C: 1, 2, 6, 12

20. Option (4) is correct.

There are four shelves between items B and C.

Solution for Questions 21 to 24:

Given, six players: T, U, W, X, Y, Z

3 rounds are players: compulsory and more chances based bulls eye.

Total score of player = sum of all round

Given,

Point 1: Score T = U = Y

Point 2: except 1 player everyone have a score of multiple of 3.

Point 4: Bulls eye in round 2 = 2 [Bulls eye in Round 3] and total bulls eye as per the table is 9.

So, in round 3 have 2 bulls eye.

As if round 3 = 1 bull eye

then Round 2 = 2
and Round 3 = 6 } not possible

If round 3 = 3 bulls eye then

Round 2 = 6
Round 3 = 0 } not possible

So, bulls eye

Round 3 = 2

Round 2 = 4

Round 1 = 3

Now, Score of U = [Two bulls eye] + [x] + [1 + 2]

= [5 + 5] + x + [3]

= 13 + x

Possible value of x = 2

[Because sum must be divisible by 3]

So, Score of U = [5, 5, 2, 1, 2]

[order may change]

So, now score of T = U = Y = 15

Now, given table as follows:

	Round 1	Round 2	Round 3	Round 4	Round 5	Round 6
T	1/5	4	1/5	5	NP	NP
U	5/5/2	5/5/2	5/5/2	1	2	NP
W	1/2/3/4	4	1/2/3/4			NP
X	5	5	5	1	5	1/2/3/5
Y	2/5	2/5	3	5		NP
Z	-	-	-	5	5	NP

Now, know that T & Z scored same in round 1 and diff. in round 3

If T round 1 = 1 and Z is round 1 = 1

So, Z round 3 and T round 3 = 5 which violets 5.

So, $\boxed{\text{T Round 1 = 5 and Z Round 1 = 5}}$

and $\boxed{\text{U Round 3 = 5}}$

and U Round 2 = 5 & U Round 1 = 2

Y Round 1 = 2 & Y Round 2 = 5

Now, Bulls eye in Round 2

= 2 [Bulls eye in Round 3]

	Round 1	Round 2	Round 3	Round 4	Round 5	Round 6
T	5	4	1	5	NP	NP
U	2	5	5	1	2	NP
W	1/2/3/4	4	1/2/3/4	NP	NP	
X	5	3	5	1	5	1/2/3/4/5
Y	2	5	3	5	NP	NP
Z						

Maximum score may be X or Z

Let Z is maximum then only possible value = 23

So, W = 11 according to point 3.

But that violets point 2

So, maximum score must be X.

Score X = 25

and Y = 12

Finally

	Round 1	Round 2	Round 3
W	4	4	4
Z	5	5	4

X round 6 = 25

21. Option (1) is correct.

Highest score = 25.

22. Option (4) is correct.

Score of Z = 5 + 5 + 4 + 5 + 5 = 24

23. Option (4) is correct.

Xyla was highest scorer.

24. Option (4) is correct.

Tanzi's score in round 3 = 1

Solution for Questions 25 to 28:

	B	H	A	A	G	F
	A	H	J	F	K	F
A	A	F	G	C	A	F

Now, F + F = F only if F = ϕ

In two digit sum possible carry is 1.

So, A = 1

Now,

	B	H	1	1	G	0
	1	H	J	0	K	0
1	1	0	G	C	1	0

Now, H + H = 0 only when $\boxed{H = 5}$

and B + 1 + 1 = 11 means $\boxed{B = 9}$

Till now, F = 0, A = 1, H = 5, B = 9

Given G + K = 11 so possible value

(G, K) = (3, 8) (4, 7)

So, G = J + 1 or J = G – 1

[from column 1]

If, G = 3 then J = 2

We know that if G + K = 11 then according to column 4

$\boxed{C = 2}$

So, J = 2 not possible

If, G = 8 and K = 3, then J = 7 [possible]

G = 4 & K = 7, then J = 3 [possible]

G = 7 & K = 4, then J = 6 [possible]

25. Correct answer is [1].

26. Correct answer is [9].

27. Correct answer is [7].

28. Correct answer is [6].

Solution for Questions 29 to 32:

Total performance = 8

Performers = P, Q, R, S

Music composer = A, B, G, D

Point 3: 1st performance by P and composed by B.

Point 4: Last performance by R and composed by G.

1 2 3 4 5 6 7 8

Performer P __ __ __ __ __ __ B

Composer R __ __ __ __ __ __ G

As sequence from 1 to 4 will be same from point 5 to 8

So, 4th performance $\xrightarrow{\text{by}}$ R

5th performance $\xrightarrow{\text{by}}$ P

As two performance one consecutive composed by A so that must be 4 and 5

So, till now

1st	2nd	3rd	4th	5th	6th	7th	8th
P			R	P			R
B			A	A			G

Point 1: No composer assigned to Q if he assigned to P.

PV QX

Point 2: No composer assigned to S if he assigned to R.

RV SX

Point 5 : The number of performances between item assigned by each of the remaining composer was same.

Performance	1st	2nd	3rd	4th	5th	6th	7th	8th
Performer	P	S	Q	R	P	S	Q	R
Composer	B	D	G	A	A	B	D	G

29. Option (1) is correct.

From the above data table we can conclude that the second performance is composed by Dyu.

30. Option (4) is correct.

From the above data table we can conclude that Queen did not perform any item composed by Gagan is false.

31. Option (1) is correct.

From the above data table we can conclude that the sixth performance is composed by Badal.

32. Option (4) is correct.

From the above data table we can conclude that the first and sixth performances are directed by same person Badal.

Quantitative Aptitude (QA)

1. Correct answer is [20].

Assuming the number of students = $100x$

Hence, the number of girls = $60x$ and the number of boys = $40x$

We have, $60x - 40x = 30$

$\Rightarrow x = 1.5$

The number of girls = $60 \times 1.5 = 90$

Number of girls that pass $= 68x - 30$

$= 68 \times 1.5 - 30$

$= 102 - 30$

$= 72$

The number of girls who do not pass $= 90 - 72$

$= 18$

Hence, the percentage of girls who do not pass

$= \frac{18}{100} \times 90$

$= 20$

2. Option (2) is correct.

We have,

$$(5.55)^x = 1000$$

$$\Rightarrow \quad (5.55)^x = 10^3$$

Taking log on both the sides,

$$x\log_{10}(5.55) = 3$$

$$\Rightarrow \quad \log_{10}(5.55) = \frac{3}{x}$$

$$\Rightarrow \quad 1\log_{10}(10 \times 5.55) = \frac{3}{x}$$

$$\Rightarrow \quad 1\log_{10}(0.555) + 1 = \frac{3}{x} \quad \text{...(i)}$$

Also, we have been given

$$(0.555)^y = 1000$$

Taking log on both the sides,

$$y\log_{10}(0.555) = 3$$

$$\Rightarrow \quad \log_{10}(5.55) = \frac{3}{y} \quad \text{...(ii)}$$

From (i) and (ii)

$$\frac{3}{y} + 1 = \frac{3}{x}$$

Hence, $\frac{1}{x} - \frac{1}{y} = 3$

3. Correct answer is [3920].

The number of paths from (1, 1) to (8, 10) via (4, 6) = The number of paths from (1, 1) to (4, 6) × The number of paths from (4, 6) to (8, 10)

To calculate the number of paths from (1, 1) to (4, 6), 4 – 1 = 3 steps in x-direction and 6 – 1 = 5 steps in y-direction.

Hence, the number of paths from (1, 1) to (4, 6) $= 5 + 3\ C_3 = 8\ C_3 = 56$

To calculate the number of paths from (4, 6) to (8, 10), 8 – 4 = 4 steps in x-directions and 10 – 6 = 4 steps in y-direction.

Hence, the number of paths from (4, 6) to (8, 10) $= 8C_4 = 70$

The number of paths from (1, 1) to (8, 10) via (4, 6) = 56 × 70 = 3920.

4. Option (4) is correct.

Let the number of members playing all three games be x.

Given, that all the members play at least one of these three games, hence the union of these three sets = 256.

Therefore,

$256 = 144 + 123 + 132) - (58 + 25 + 63) + x$

or $x = 3$.

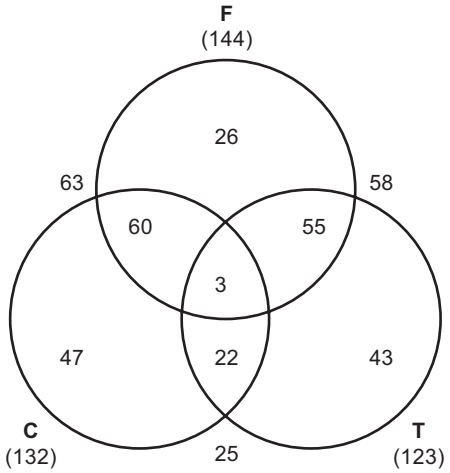

Fitting the numbers in the venn diagram, we get

Hence, the number of members playing only tennis = 43.

5. Option (4) is correct.

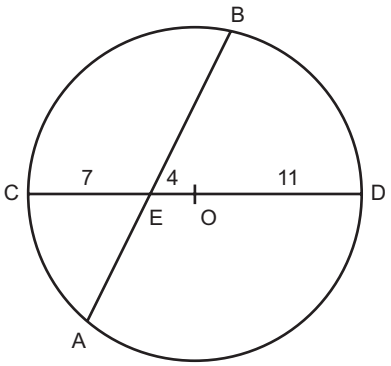

In figure AE × BE = CE × DE (Ptolemy Theorem)

$\Rightarrow \quad 7 \times 15 = x(20.5 - x)$

(Assuming AE = x)

$\Rightarrow \quad 210 = x(41 - 2x)$

$\Rightarrow \quad 2x^2 - 41x + 210 = 0$

$\Rightarrow \quad x = 10$ or $x = 10.5$

$\Rightarrow \quad$ AE = 10 or AE = 10.5

Hence, BE = 20.5 – 10 = 10.5 or

BE = 20.5 – 10.5 = 10

Required difference = 10.5 – 10 = 0.5

6. Option (3) is correct.

Assuming the maximum marks = $100x$, then Meena got $40x$

After increasing her score by 50%, she will get $40 \times 1.5 = 60$

Passing score = $60x + 35$

Post review score after 20% increase

$= 60x \times 1.2 = 72x$

$\Rightarrow$ Hence, $60x + 35 + 7 = 72x$

$\Rightarrow \quad 12x = 42$

$\Rightarrow \quad x = 3.5$

Maximum marks = 350 and

Passing marks = 210 + 35 = 245

Passing percentage = $245 \times \dfrac{100}{350} = 70$

7. Option (1) is correct.

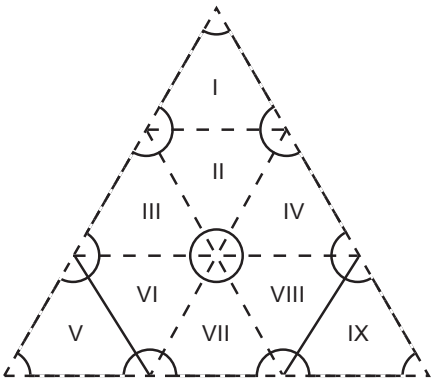

The given figure can be divided into 9 regions or equilateral triangles of equal areas as shown below,

Now, the hexagon consists of 6 regions and the triangle consists of 9 regions.

Hence, the ratio of areas = $\dfrac{6}{9} = 2 : 3$

8. Correct answer is [9].

If we put $x = 0$, we get $y = 9$

If we put $y = 0$, we get $x = 15$

So, points are (15, 0), (0, 9), (0, 0)

And for right angled triangle circumradius is half of diameter

Here, $(\text{diameter})^2 = 225 + 81$

$= 306$

$\Rightarrow \quad$ diameter = 17.49

So, radius

$= 17.49/2 = 8.74$

So, nearest integer will be 9.

9. Correct answer is [10].

Case 1: m is even.

Given, $\quad 8f(m + 1) - f(m) = 2$

$\Rightarrow \quad 8(m + 1 + 3) - m(m + 1) = 2$

$\Rightarrow \quad 8m + 32 - m^2 - m = 2$

$\Rightarrow \quad m^2 - 7m + 30 = 0$

$\Rightarrow \quad (m - 10)(m + 3) = 0$

$\Rightarrow \quad m = 10$ or -3

As m is positive integer, the only possible value of $m = 10$.

Case 2:

If m is odd, then there is no positive solution.

10. Option (4) is correct.

We can transform each of the options for 'n' years.

$$(997)2^{14} + 3 \equiv (p-3)2^{n-1} + 3$$
$$(1003)2^{15} + 6 \equiv (p+3)2^{n} + 6$$
$$(1003)2^{15} - 3 \equiv (p+3)2^{n} - 3$$
$$(997)^{15} - 3 \equiv (p-3)^{n} - 3$$

As per the condition, in one year, the population 'p' becomes '$3 + 2p$'

Putting the value of $n = 1$ in each option, and checking to get $3 + 2p$, we have

$$(p-3)2^{n-1} + 3 \equiv 3 \neq 3 + 2p$$
$$(p+3)2^{n} + 6 \equiv (p+3)2 + 6 \neq 3 + 2p$$
$$(1003)2^{15} - 3 \equiv (p+3)2 - 3 = 3 = + 2p$$
$$(p-3)^{n} - 3 \equiv (\mathrm{p}-3) - 3 \neq \mathrm{p} - 6$$

11. Correct answer is [9].

Assuming the amount invested was $200x$ and $100x$, then the fixed deposit investment $= 1500000 - 300x$

Hence, the interest from both the investments

$= 200x \times \dfrac{4}{100} = 8x$ and

$100x \times \dfrac{3}{100} = 3x$

Interest from the fixed deposit

$= (1500000\text{-}300x) \times \dfrac{6}{100} = 90000 - 18x$

Hence, the total interest $= 90000 - 18x + 8x + 3x = 90000 - 7x$

$= 76000$

$\Rightarrow \quad 7x = 14000$

$\Rightarrow \quad x = 2000$

Hence, the fixed deposit investment

$= 1500000 - (300 \times 2000) = 900000$

$= 9$ lakhs

12. Option (3) is correct.

If the numbers be x, y and $x > y$ then,

$$xy = 616 \quad \text{...(i)}$$

$$\frac{x^3 - y^3}{(x-y)^3} = \frac{157}{3} \quad \text{...(ii)}$$

From (ii), we have

$$3(x^2 + xy + y^2) = 157(x^2 + y^2 - 2xy)$$
$$154(x^2 + 2xy + y^2) = 625xy = 625 \times 616$$
$$(x+y)^2 = 625 \times 4$$
$$\Rightarrow \quad (x+y)^2 = (25 \times 2)^2$$
$$\Rightarrow \quad x + y = 50$$

13. Option (3) is correct.

Assuming the cost price of pen $= 100p$ and the cost price of book $= 100b$

So, on selling a pen at 5%, loss and a book at 15% gain,

net gain $= -5p + 15b =$ ₹7 ...(i)

On selling the pen at 5%, gain and the book at 10% gain,

net gain $= 5p + 10b =$ ₹13 ...(ii)

Solving we get, $25b =$ ₹20

Hence, $100b = 20 \times 4 =$ ₹80

14. Option (1) is correct.

Let, the speed of cars be a and b and the distance be d.

Minimum time taken by 1st car = 6 hours,

For maximum difference in time taken by both of them, car 1 has to start at 10:00 a.m. and car 2 has to start at 11:00 a.m.

Hence, car 2 will take 5 hours.

Hence, the speed of Car 2 to Car 1 will be 6 : 5.

Speed of Car 2 will exceed Car 1 by

$\dfrac{(6-5)}{5} \times 100 = 20\%$

15. Option (1) is correct.

Assume, A completes x units of work in a day and B completes y units of work in a day and the total number of units in a work is 1 unit.

Hence, $\quad 12(x + y) = 1 \quad$ ...(i)

Also, $\quad 9\left[\dfrac{x}{2} + 3y\right] = 1 \quad$ ...(ii)

From both equations, we get,

$$12(x + y) = 9\left[\frac{x}{2} + 3y\right]$$
$$\Rightarrow \quad 4x + 4y = \frac{3x}{2} + 9y$$
$$\Rightarrow \quad \frac{5x}{2} = 5y$$
$$\Rightarrow \quad x = 2y$$

Substituting the value of y in equation (i), we get

$$12\left(\frac{3x}{2}\right) = 1$$
$$\Rightarrow \quad a = \frac{1}{18}$$

Hence, the number of days required by

$$A = \frac{1}{\left(\frac{1}{18}\right)} = 18 \text{ days}$$

16. Correct answer is [6144].

If $n = 1, a_1 = 3(2^{1+1} - 2) = 6 = 3 \times 2^1$

If $n = 2, a_1 + a_2 = 3(2^{2+1} - 2) = 18$

$\Rightarrow a_2 = 18 - a_1 = 12 = 3 \times 2^2$

If $n = 3, a_1 + a_2 + +a_3 = 3(2^{3+1} - 2) = 42$

$\Rightarrow a_3 = 42 - (a_1 + a_2) = 24 = 3 \times 2^3$

Following the pattern, $a_n = 3 \times 2^n$

Therefore, $a_{11} = 3 \times 2^{11}$

$= 6144$

17. Option (4) is correct.

$2\cos(x(x + 1) = 2^x + 2^{-x}$

The maximum value of LHS is 2

when $\cos(x(x + 1)$ is 1 and the minimum value of RHS is 2 using

AM ≥ GM

Hence, LHS and RHS can only be equal when both sides are 2.

For LHS, $\cos x(x + 1) = 1$

$\Rightarrow \quad x(x + 1) = 0$

$\Rightarrow \quad x = 0, -1$

For RHS minimum value,

$x = 0$

18. Option (1) is correct.

Assuming the income of Bimla = 100, then the income of Amala = 120.

And the income of Kamala $120 \times \frac{100}{80} = 150$

If Kamala's income goes down by 4%, then new income of Kamala

$= 150 - 150\left(\frac{4}{100}\right) = 144$

If Bimla's income goes up by 10 percent, her new income will be $100 + 100\left(\frac{10}{100}\right) = 110$

Hence, Kamala's income will exceed Bimla income by $(144 - 110) \times \frac{100}{110} = 31$

19. Correct answer is [880].

A beats B by 11 meters. When B completes the 11 metres, there is a lead of 80 meters to C

So, C must have travelled only

$90 - 80 = 10$ metres

When B travels 11 metres, C travels only 10 metres

Ratio of distance travelled by second and third horse are $11x$ and $10x$, respectively

We know that the second horse beats the third horse by 80 meters.

Hence, $11x - 10x = 80$

$\Rightarrow \quad x = 80$

So, Length of the track = Distance travelled by the second horse = 11 × 80 = 880 metres

20. Option (1) is correct.

For such questions, we can take value of $n = 1$. The right option must give the first term i.e., $\frac{1}{\sqrt{a_1} + \sqrt{a_2}}$

Only Option (1) satisfies.

21.

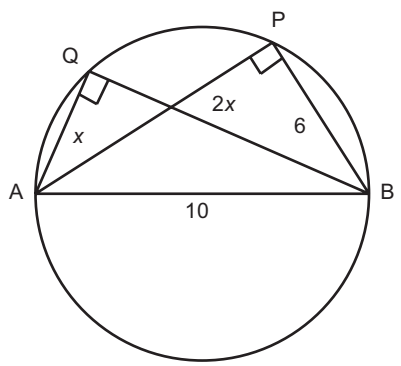

Option (3) is correct.

$\angle APB = \angle AQB = 90°$ {angle in a semicircle is a right angle}

Also, let AQ = x. So, AP = $2x$

In Right ΔAPB, $AP^2 = AB^2 - BP^2$

$\Rightarrow \quad AP^2 = 10^2 - 6^2 = 8^2$

$\Rightarrow \quad AP = 8$

$\Rightarrow \quad 2x = 8$

$\Rightarrow \quad x = 4$

Similarly, in Right ΔAQB

$BQ^2 = AB^2 - AQ^2$

$\Rightarrow \quad BQ^2 = 10^2 - 4^2 = 84$

$\Rightarrow \quad BQ = \sqrt{84} \approx 9.1$

22. Option (1) is correct.

Since, Amal's journey time is equal his average speed will be simple arithmetic mean of speeds

$= \frac{1}{3}(10 + 20 + 30) = 20$ km/hr

Since, Bimal's distance is same, his average speed will be the Harmonic mean of the speeds

$= \frac{3}{\left(\frac{1}{10} + \frac{1}{20} + \frac{1}{30}\right)} = 180/11$ km/hr

Hence, the ratio of times will be inversely proportional to the speeds.

Time for Bimal : Time for Amal

$= 20 : \frac{180}{11} = 11 : 9$

Hence, the percentage by which Bimal's time exceeds Amal's time

$= 11 - \frac{9}{9} = \frac{2}{9} \times 100 = 22\%$

23. Option (4) is correct.

Assuming the investment of Amala, Bina, and Gouri be $300x$, $400x$ and $500x$, hence, their interest incomes will be

$300x \times \frac{6}{100} = 18x$, $400x \times \frac{5}{100} = 20x$ and

$500x \times \frac{4}{100} = 20x$

Given, Bina's interest income exceeds Amala by

$20x - 18x = 2x = 250$

$\Rightarrow \quad x = 125$

Now, total interest income $= 18x + 20x + 20x$
$= 58x = 58 \times 125$

$= 7250$

24. Option (3) is correct.

$\left(\sqrt{2}^{\,19} 3^4 4^2 9^m 8^n\right) = 3^n 16^m (4\sqrt{64})$

$\Rightarrow 2^{19/2} \times 3^4 \times 2^4 \times 3^{2m} \times 2^{3n} = 3^n \times 2^{4m} \times 2^{3/2}$

$\Rightarrow 2^{(19/2 + 4 + 3n)} \times 3^{(4 + 2m)} = 2^{(4m + 3)} \times 3^n$

Comparing the powers of same bases, we get

$\frac{19}{2} + 4 + 3n = 4m + \frac{3}{2}$ ...(i)

$4 + 2m = n$ ...(ii)

Substitute the value of n from (ii) in (i) and solving for m, we get $m = -12$

25. Option (1) is correct.

1 L of liquid 1 weighs 1.0 kg

1 L of liquid 2 weighs 0.8 kg

1 L of mixture weighs $2 \times 0.48 = 0.96$ kg

Let the mixture contain $a\%$ of liquid 1 and $(100 - a)\%$ of liquid 2, in terms of volume.

Using Alligation

$(a/100)$ $(1 - a/100)$

1 0.8

0.96

0.16 : 0.04

$\Rightarrow \frac{a/100}{1 - a/100} = 0.16/0.04$

$\Rightarrow \quad a = 80\%$

Thus, the percentage of liquid 1 in the mixture, in terms of volume, is 80%

26. Option (1) is correct.

$\log_5 (x + y) + \log_5 (x - y) = 3$

$\Rightarrow \quad 1\log_5 [(x + y)(x - y)] = 3$

$\Rightarrow \quad (x + y)(x - y) = 5^3 = 125$

$\Rightarrow \quad x^2 - y^2 = 125$ ...(i)

And $\log_2 y - \log_2 x = 1 - \log_2 3$.

$\Rightarrow \quad 1\log_2 \left(\frac{y}{x}\right) = \log_2 2 - \log_2 3$

$\Rightarrow \quad \log_2 \left(\frac{y}{x}\right) = \log_2 \left(\frac{2}{3}\right)$

$\Rightarrow \quad \frac{y}{x} = \frac{2}{3}$

Let $x = 3k$ and $y = 2k$. Putting the values in (i)

$(3k)^2 - (2k)^2 = 125$

$\Rightarrow \quad 5k^2 = 125$

$\Rightarrow \quad k = 5$

Hence, $x \times y = 3k \times 2k = 6 \times 25 = 150$

27. Option (2) is correct.

Let dimensions of the brick are a, b and c and the diagonals are $3, 2\sqrt{3}$ and $\sqrt{15}$

Therefore, $a^2 + b^2 = 3^2$ ...(i)

$b^2 + c^2 = (2\sqrt{3})^2$ ...(ii)

$c^2 + a^2 = (\sqrt{15})^2$ ...(iii)

Thus,

$a^2 + b^2 + c^2 = 18$

Solving we get $a = \sqrt{6}$ $b = 3c = \sqrt{3}$

Hence, $b : c = 1 : \sqrt{3}$

28. Correct answer is [2].

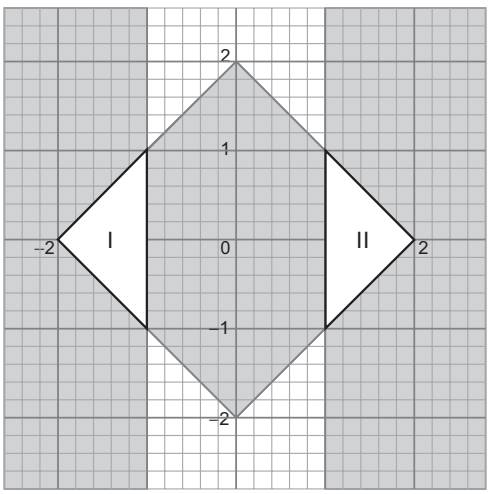

Sum of the area of region I and II is the required area.

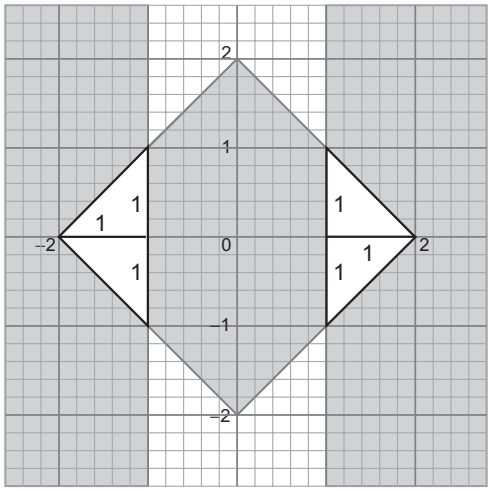

for the condition this to be true

$|x| + |y| <= 2$, the area will be a square with vertices (–2, 0) (2, 0)(0, –2)(0, 2)

Now we need to subtract the area which does not satisfy the condition $|x| \geq = 1$

Area of Set will be the area of Non Overlapping Part $= 2 \times (\frac{1}{2}) \times$ base $\times$ height $= 2 \times (\frac{1}{2}) \times 1 \times 2 = 2$

29. Correct answer is [5].

$$|x|(6x^2 + 1) = 5x^2$$

Clearly 0 satisfies the equation so keeping it aside and now

Dividing both sides by $|x|$ we get

$$(6x^2 + 1) = 5|x|$$

let, $|x| = y$

$$(6y^2 + 1) = 5y$$

$$(6y^2 - 5y + 1) = 0$$

$\Rightarrow$ $(6y^2 - 3y - 2y + 1) = 0$

$\Rightarrow$ $(3y - 1)(2y - 1) = 0$

$\Rightarrow$ $y = \frac{1}{2}$ and $\frac{1}{3}$

$\Rightarrow$ $x = \pm\frac{1}{3}$ and $\pm\frac{1}{2}$ and 0

Hence, required number of solution = 5

30. Correct answer is [13].

Consider the work done by a man in a day = a and that by a machine = b

Since, three men and eight machines can finish a job in half the time taken by three machines and eight men to finish the same job,

Hence, the efficiency will be double.

$\Rightarrow$ $3a + 8b = 2(3b + 8a)$

$\Rightarrow$ $13a = 2b$

Hence, work done by 13 men in a day

= work done by 2 machines in a day.

$\Rightarrow$ If two machines can finish the job in 13 days, then same work will be done by 13 men in 13 days.

Hence, the required number of men = 13

31. Option (1) is correct.

This is an equation with absolute values, So we must consider:

(1) $x^2 - x - 6 = x + 2$

(2) $x^2 - x - 6 = -(x + 2)$

Thus:

(1) $x^2 - x - 6 = x + 2$

$x^2 - 2x - 8 = 0$

The roots are $x = 4$ and $x = -2$

(2) $x^2 - x - 6 = -(x + 2)$

$x^2 = 4$

$x = +2$ and $x = -2$

$x : \{4; -2; 2\}$

So, $(4) \times (-2) \times (2) = -16$

32. Option (3) is correct.

Distance covered by A in 1 revolution

$= 2 \times 30$ cm $\times \pi = 60\pi$ cm

Distance covered by B in 1 revolution

$= 2 \times 40 \times \pi = 80\pi$ cm

Assume n revolutions for B.

Since, the ratio of number of revolutions is inversely proportional to the distance covered.

Hence, the number of revolution for A : B = 4 : 3

Hence, $4x - 3x = 5000$

$\Rightarrow$ $x = 5000$

$\Rightarrow$ $3x = 15000$

$2 \times \pi \times 40 \times \frac{15000}{10000} = 12\pi$ km.

Hence, the speed $= 12\pi \times \frac{60}{45} = 16\pi$

33. Correct answer is [3].

$$f(x + y) = f(x)f(y)$$

i.e., $f(a + 1) = f(a)f(1) = 2f(a)$

i.e., $f(a + 2) = f[(a + 1) + 1]$

$= f(a + 1)f(1) = 4f(a) = 2^2f(a)$

i.e., $f(a + 3) = f[(a + 2) + 1]$

$= f(a + 2)f(1) = 8f(a) = 2^3f(a)$

and so on

$f(a+1)+f(a+2)+...+f(a+n)$

$= 2f(a) \times [1+2+2^2+2^3+ - - -+2^n]$

$= 16(2^n - 1)$

i.e., $2f(a) \times [1 + 2 + 2^2 + 2^3 + - - - + 2^n] = 2f(a) \times [1 \times (2^n - 1)/(2 - 1) = 16(2^n - 1)$

i.e., $2f(a) = 16$

i.e., $f(a) = 8$

Also, $f(2) = f(1) \times (f_1) = 2 \times 2 = 4$

$f(3) = f(2) \times (f_1) = 4 \times 2 = 8$

i.e., $f(3) = f(a)$

i.e., $a = 3$

34. Option (2) is correct.

Assume the average of 21 students other than Ramesh = x

Sum of the scores of 21 students other than Ramesh = $21x$

Hence, the average of 22 students = $x + 1$

Sum of the scores of all 22 students = $22(x + 1)$

The score of Ramesh = Sum of scores of all 22 students – Sum of the scores of 21 students other than Ramesh = $22(x + 1) - 21x = x + 22 = 82.5$ (Given)

$\Rightarrow x = 60.5$

Hence, the sum of the scores of all 22 students $= 22(x + 1) = 22 \times 61.5 = 1353$

Now the sum of the scores of students other than Gautam = $21 \times 62 = 1302$

Hence, the score of Gautam = $1353 - 1302 = 51$